التعليم فوق الجميع | education above all

Level 1
Workbook 1

Numeracy

For 6 to 7 year olds

Screen-free learning resources that build multiple skills.

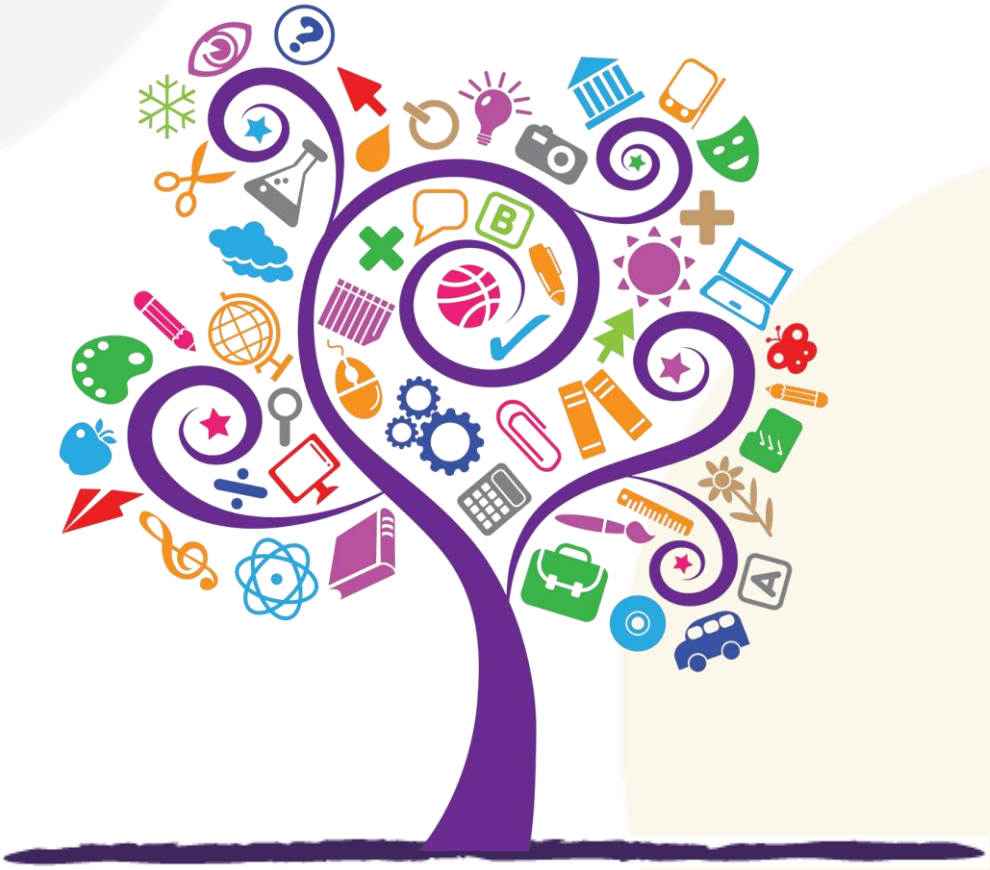

Content Partners

PRATHAM BOOKS storyweaver

DREAM a DREAM

Check if this Workbook is right for you.

education above all
التعليم فوق الجميع

Answer the following questions in 20 minutes.

1. Write the number using words:

   2 _____ 9 _____ 8 _____

2.

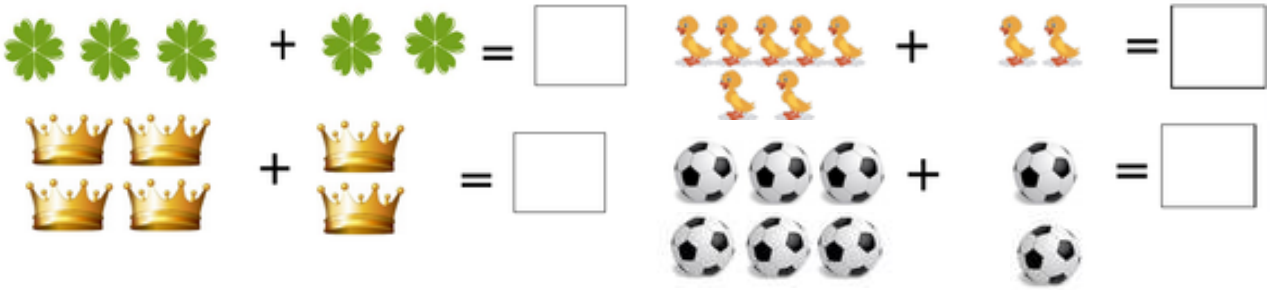

Write the total number of items:

3. Write the missing numbers:

   40, ____ , _____, 37, 36, ____, 34, 33, _____, 31

4. 8 + 2 = _____ 7 - 3 = _____

5. Arrange the numbers from biggest to smallest: 16, 20, 29, 3

6.

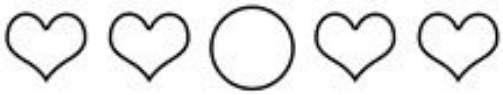

What comes next in the following patterns?

   A A B A A B _____ _____ _____

   _____ _____ _____

   1 2 5 1 2 5 _____ _____ _____

7. Draw three objects at home or that you have seen which have the following shapes: rectangle, circle, and triangle.

Check your answers using the key on the next page.

Answer Key

education above all
التعليم فوق الجميع

Give the allotted marks for each correct answer.

1. 2 **two** 9 **nine** 8 **eight** *1 mark each*

2.

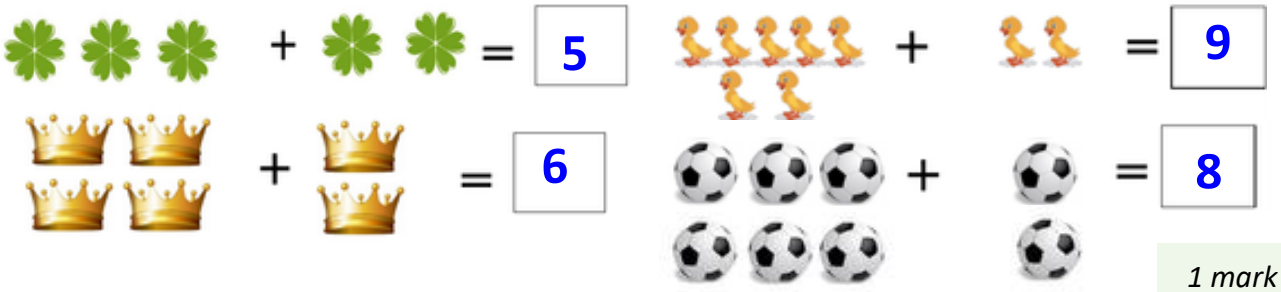

1 mark each

3. 40, **39**, **38**, 37, 36, **35**, 34, 33, **32**, 31 *1 mark each*

4. 8 + 2 = **10** 7 - 3 = **4** *1 mark each*

5. **29, 20, 16, 3** *1 mark*

6. A A B A A B **A** **A** **B** *1 mark each*

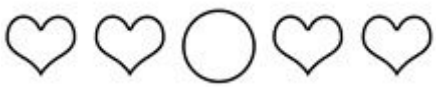

1 2 5 1 2 5 **1** **2** **5**

7.

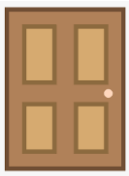

Rectangle

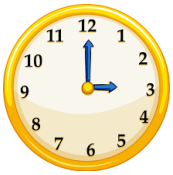

Circle

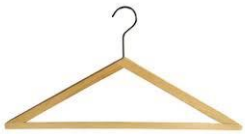

Triangle

1 mark each

(Accept any appropriate response.)

If your score is:

9 or less	Use the **Numeracy Workbook for Level 0**
10 to 16	This workbook is right for you!
17 to 20	Use the **Numeracy Workbook for Level 2**

education above all
التعليم فوق الجميع

My Learning Journey

Name: _____

Draw yourself here.

Week 1

Day 1 Day 2 Day 3 Day 4 Day 5 DONE!

Week 2

Day 1 Day 2 Day 3 Day 4 Day 5 DONE!

Week 3

Day 1 Day 2 Day 3 Day 4 Day 5 DONE!

Week 4

Day 1 Day 2 Day 3 Day 4 Day 5

WOW

If you liked this, go to our IFERB website for hundreds of more such resources. Visit https://resources.educationaboveall.org

education above all
التعليم فوق الجميع

My Emotions

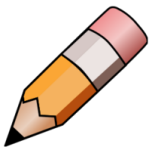

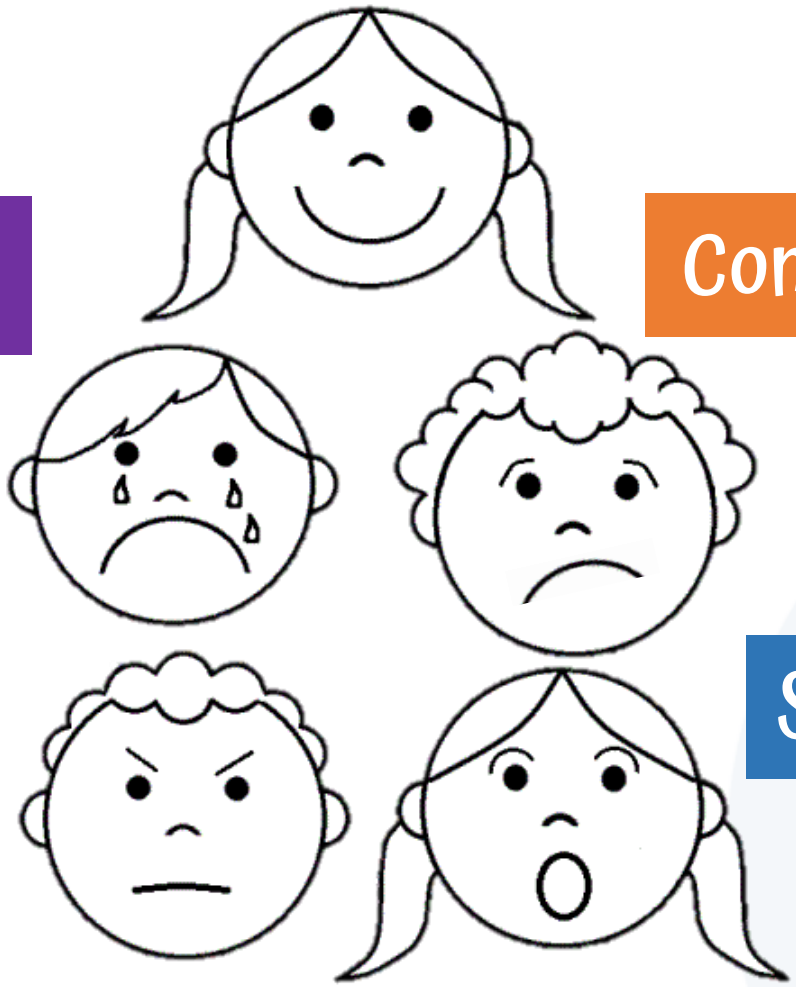

Draw how you feel **everyday** in your notebook.

Today, I feel

Happy

Sad

Confused

Angry

Scared

Week 1 Overview

education above all
التعليم فوق الجميع

Project

Number Bonds

Explore how numbers can be used to create other numbers.

Domino Count

Count the dots on dominos and make number bonds.

5

Let's Make 10!

Practise 10's number bonds though a game.

4

Adding Machine

Explore number bonds by making your own adding machine.

3

Grouping Game

Practise number bonds through a game.

1

2

My Friend

Explore the bond you share with your friend.

Materials Needed

- Paper
- Pencil
- Counters (leaves, stones, rice, etc.)
- Tape/glue

التعليم فوق الجميع | education above all

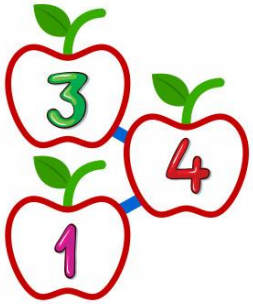

Number Bonds

Can you use numbers to create other numbers?

Locate 6 items that are a part of a whole. *(Eg: leaves are a part of a plant, sleeves are a part of a t-shirt, etc.).*

Are numbers part of a whole too? Let's find out!

Collect 4 counters *(stones, beads, etc.)* and choose 2 people.

How can you split the counters between them?

I had	**I gave _____** *(Eg: my brother)*	**I gave _____** *(Eg: my sister)*
4 counters	4	0
4 counters	3	1
4 counters		
4 counters		
4 counters		

4 is a whole number and the numbers 1, 2, and 3 are parts of it.

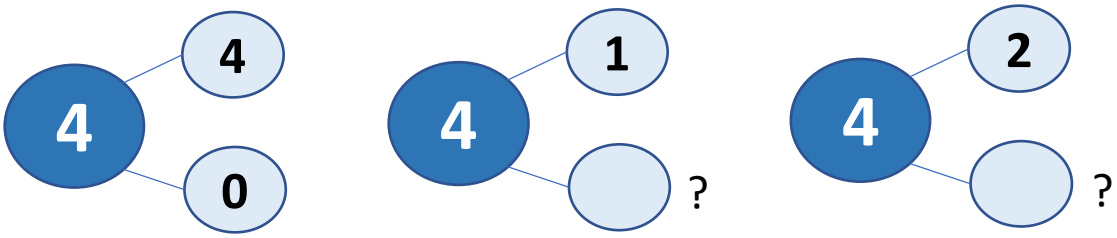

So, the number bonds for 4 are:

Repeat the activity with **3 counters** and **5 counters**.

Draw the number bonds.

education above all
التعليم فوق الجميع

Grouping Game

5 or more players
1 narrator

How to Play

- Players form a circle and begin walking and clapping.
- The narrator will say a number from 1 to 5.

  Players quickly get into groups of that number.
- The players who are not in a group are out.
- Draw the number bonds you observe.

Make groups of 3!

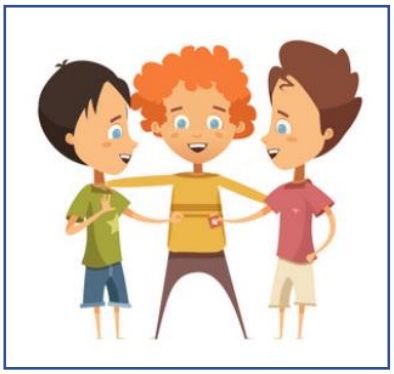

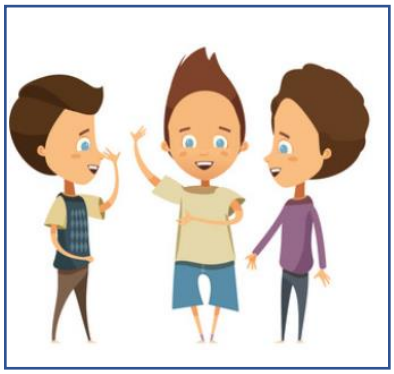

(Total no. players in the game)

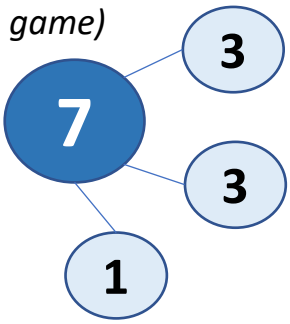

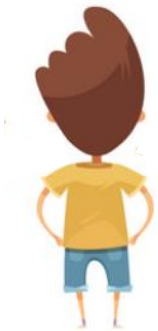

Uh-oh! I'm out!

The last pair of players are the winners!

education above all
التعليم فوق الجميع

Number Bonds

In how many ways can you split 6 counters between 2 people?

I had	I gave _____	I gave _____
6 counters	6	0
6 counters	5	1
6 counters		
6 counters		
6 counters		
6 counters		
6 counters		

When is the division fair (split equally)? When is it unfair?

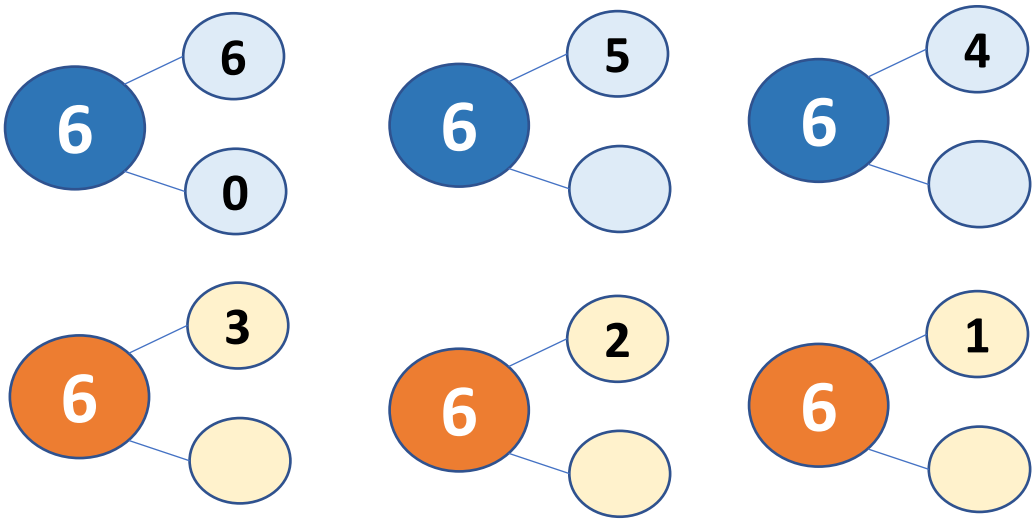

Fill in the number bonds for 6.

Repeat the activity with **7 counters** and draw the number bonds.

education above all
التعليم فوق الجميع

My Friend

Just like numbers have bonds, we bond with people too. They are our friends or family.

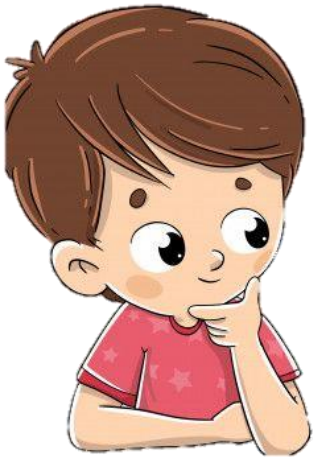

Think of one person you bond well with. Fill the table:

My name: _____

What I am good at: _____

What I like to eat: _____

What I like about my friend: _____

My friend's name: _____

What my friend is good at: _____

What my friend likes to eat: _____

What my friend likes about me: _____

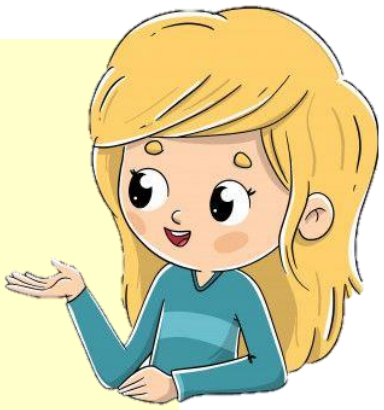

- Is your friend just like you or very different from you?
- What are some things that are nice to have in common with our friends?
- Can we be different from each other and still be friends?

education above all
التعليم فوق الجميع

Number Bonds

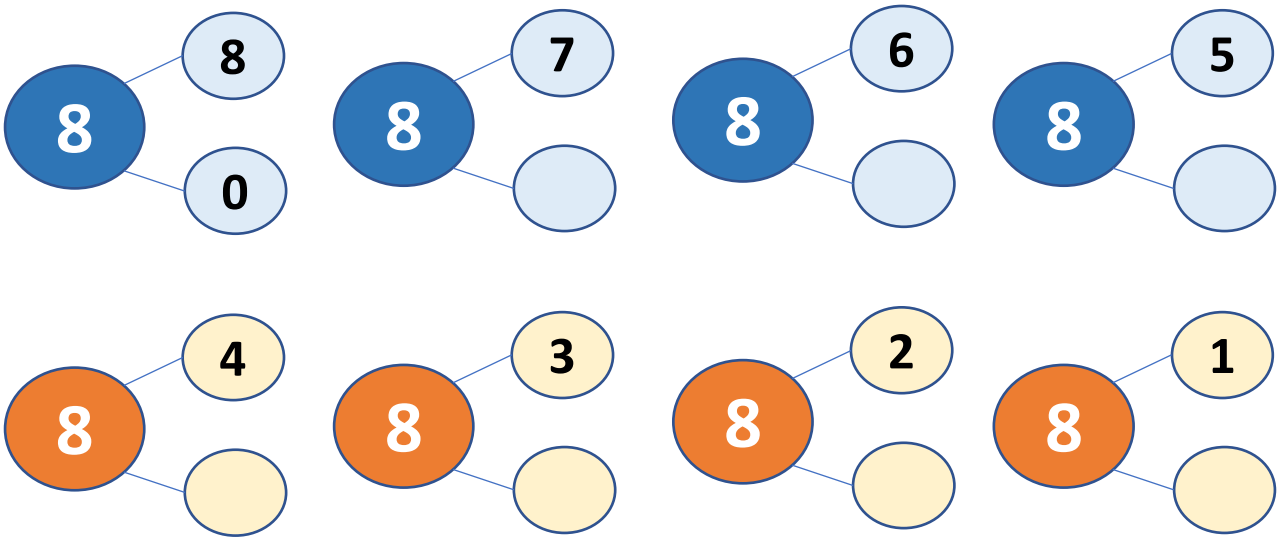

Explore the different ways in which **8 counters** can be split between 2 people. Complete the number bonds below.

Are there more fair ways to split the number between more people?

Repeat the activity with **9 counters** and draw the number bonds.

Let's Revise!

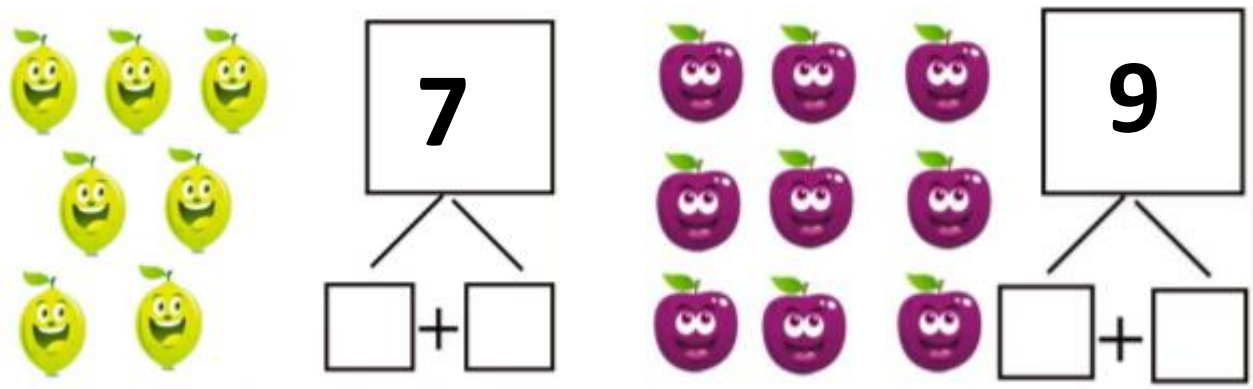

Count the items and note down all the different number bonds you can create:

education above all
التعليم فوق الجميع

Adding Machine

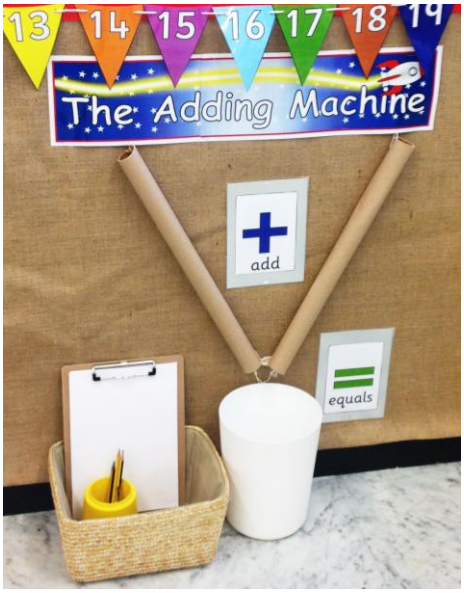

- Fold two pieces of paper to create 2 cylindrical tubes.
- Stick them on the wall in a V-shape.
- Below the two tubes, place a bucket or container.

Pass some counters through the tubes and note down the final number you see. Write out the number bonds.

Example

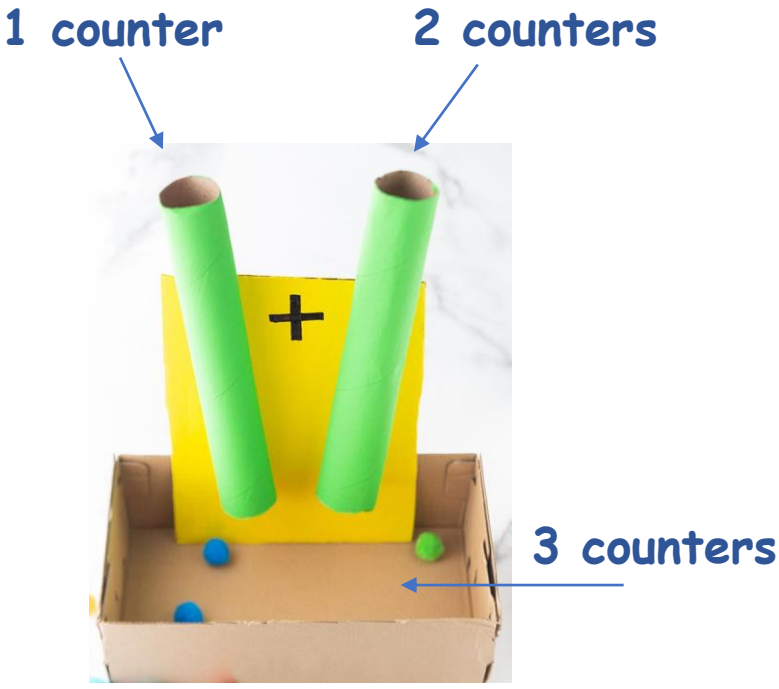

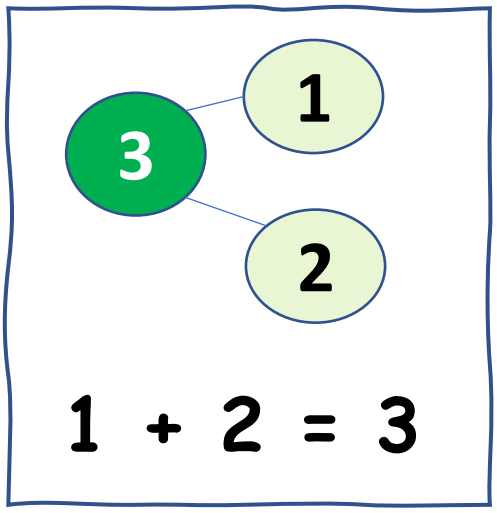

Create 6 different number bonds using your Adding Machine.

education above all
التعليم فوق الجميع

Number Bonds

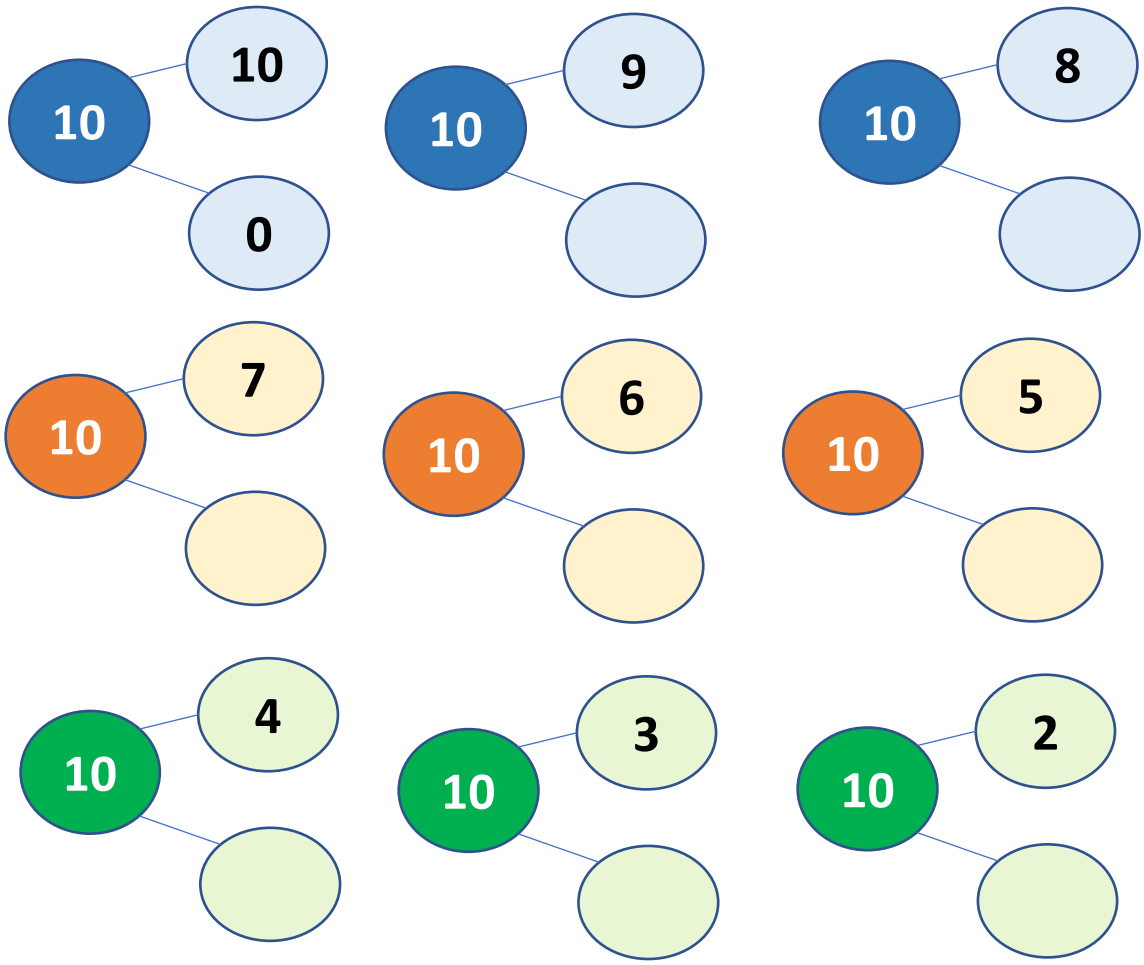

Explore the different ways in which **10 counters** can be split between 2 people. Complete the number bonds below.

Let's Revise!

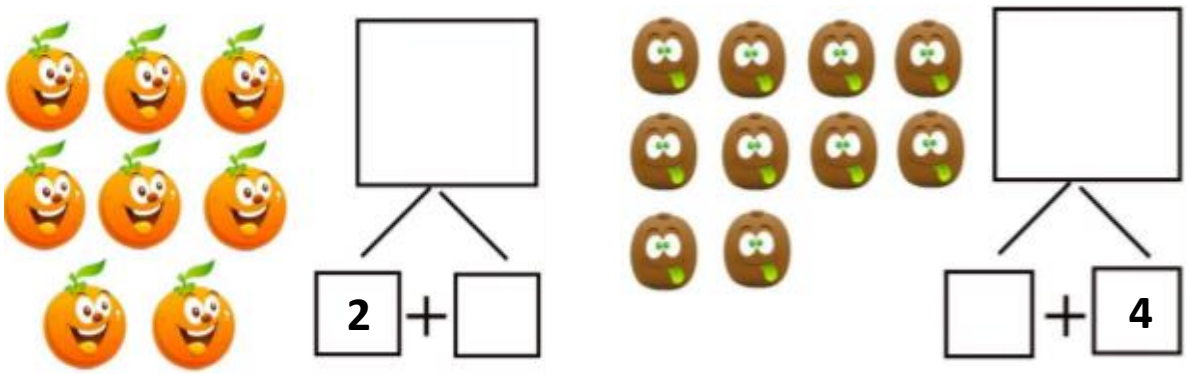

Count the items and fill the number bonds.

education above all
التعليم فوق الجميع

Let's Make 10!

4 or more players
1 narrator

Game Set-Up

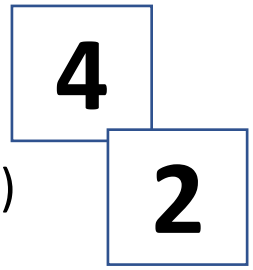

Each team should have:

Number cards (1 to 9) **OR** Counters (from 1 to 9)

How to Play

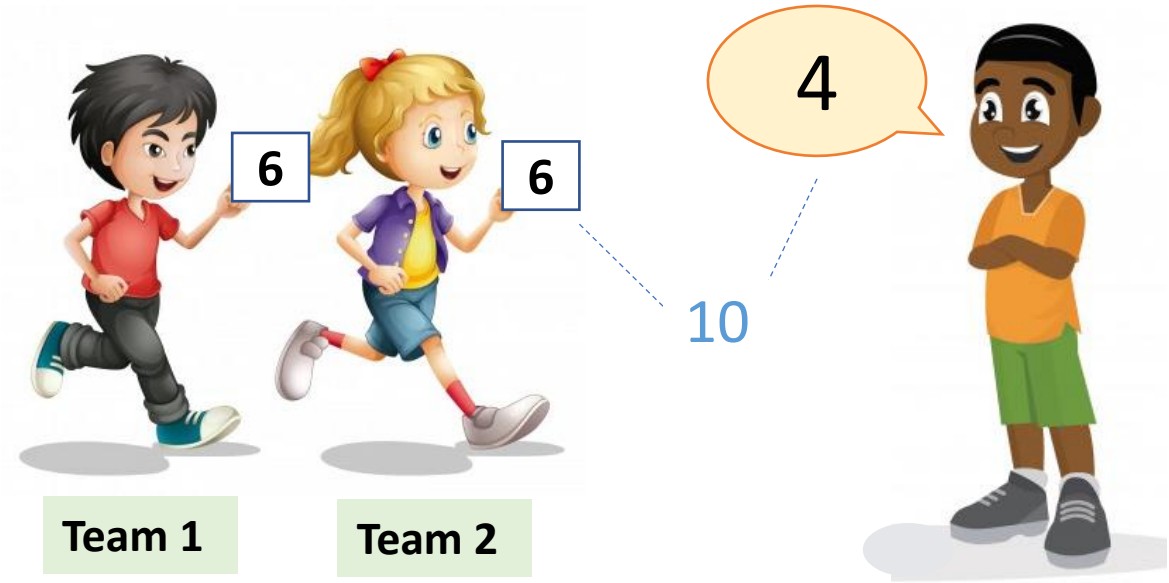

- Create 2 teams. Split the number cards/counters among team members.
- All players should stand 10 to 15 steps from the narrator.
- The narrator will say a number from 1 to 9 out loud.
- The player who has the card to make the number 10 with the called-out number runs to the person.
- The player who reaches first to make the number bond earns **1 point** for the team.

education above all
التعليم فوق الجميع

Number Bonds

Activity Set-Up

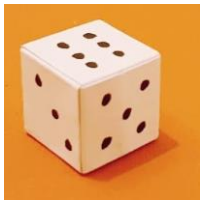

With an adult's help, make a die.

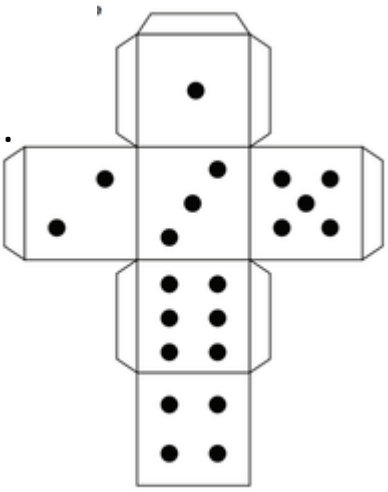

- Draw and cut the picture.
- Fold along the lines and stick together to form a cube.

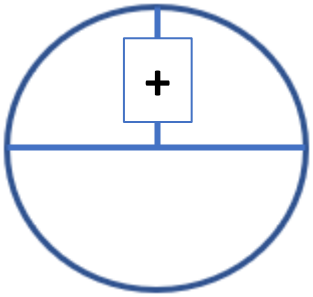

- On paper (or the ground), draw this shape. Add a '+' sign as shown.
- Keep 10 counters/small stones ready.

Activity Time!

- Roll the die. Place that many counters in the first section.
- Roll the dice again. Place that many counters in the second section.
- Add the counters in the third section.

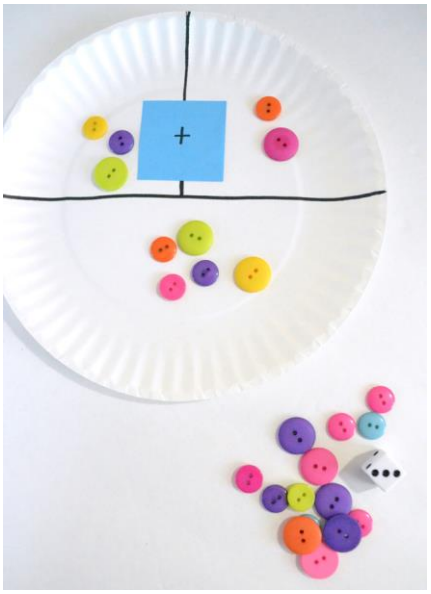

- Draw the number bond.

Create 6 such number bonds.

- Can you use numbers to create other numbers?
- Where are number bonds used in daily life?

Day 5 Worksheet DOMINO COUNT

education above all
التعليم فوق الجميع

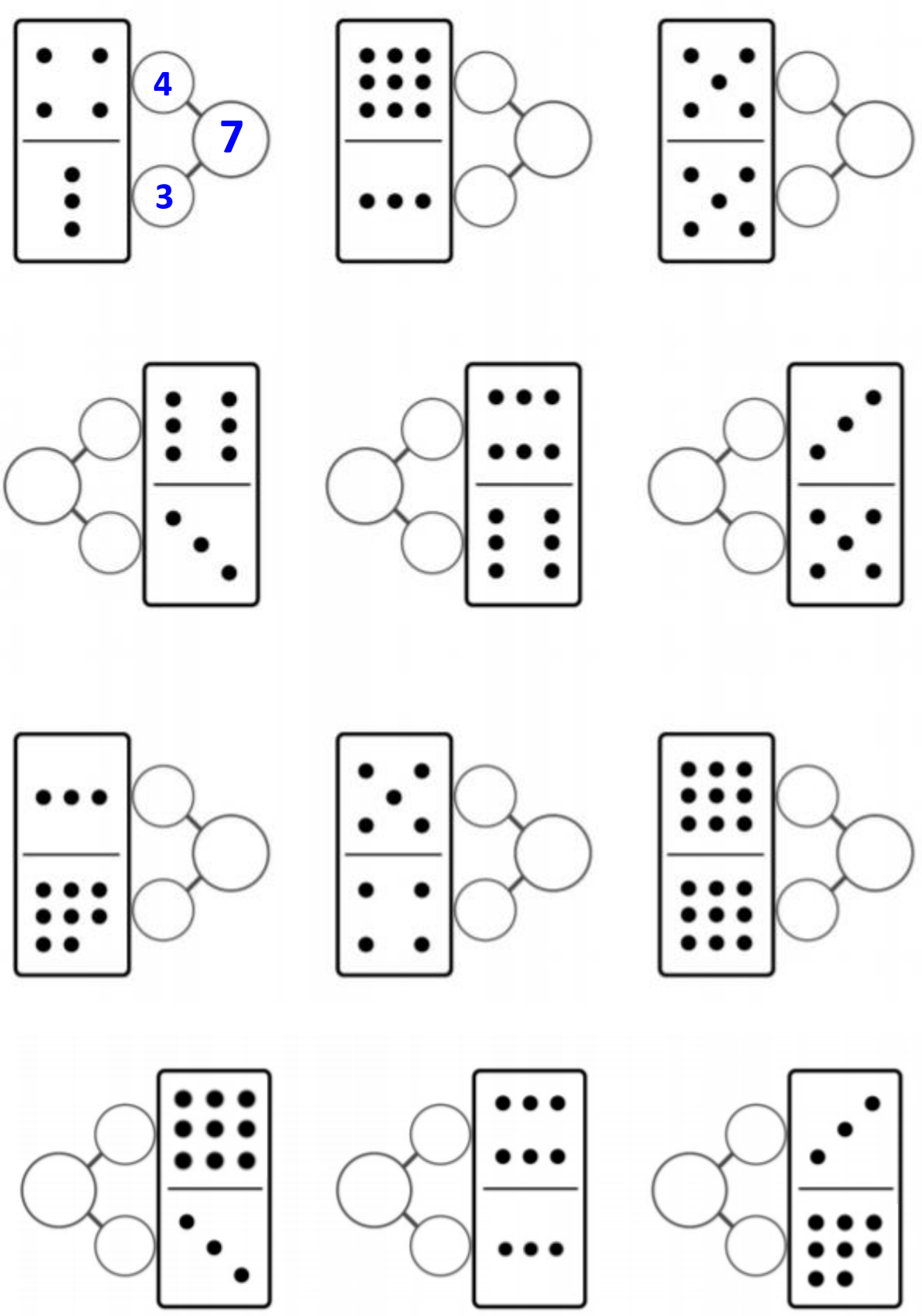

Count the dots on each domino. Write it and add them.

Weekly Reflection

education above all
التعليم فوق الجميع

Did I enjoy learning this week?

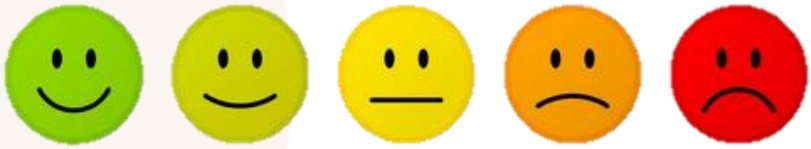

What are some new things I learned?

What did I do well?

What can I do better next week?

If you liked this, go to our IFERB website for hundreds of more such resources. Visit https://resources.educationaboveall.org

Week 2 Overview

education above all
التعليم فوق الجميع

Project

My Place Value Machine

Explore the place values of numbers.

Many Forms

Explore different ways to show a number through this game.

5

Math Signs

Challenge your peers and practise place values!

4

Garden of Leaves

Count and observe the beauty of leaves around you.

3

Number Names

Practise writing number names from 11 to 15.

1

2

Number Names

Practise writing number names from 16 to 20.

Materials Needed

- Paper
- Pencil
- Thread
- Glue / Tape and Scissors
- Counters (beads/ small stones, etc.)
- Dice
- Think Sticks

التعليم فوق الجميع education above all

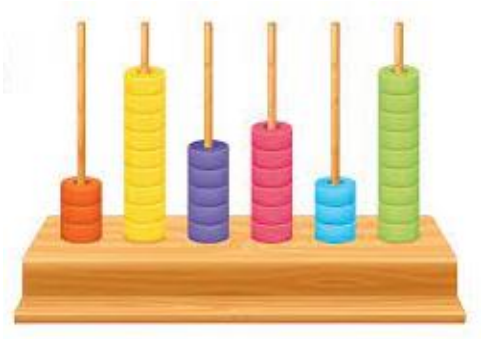

My Place Value Machine

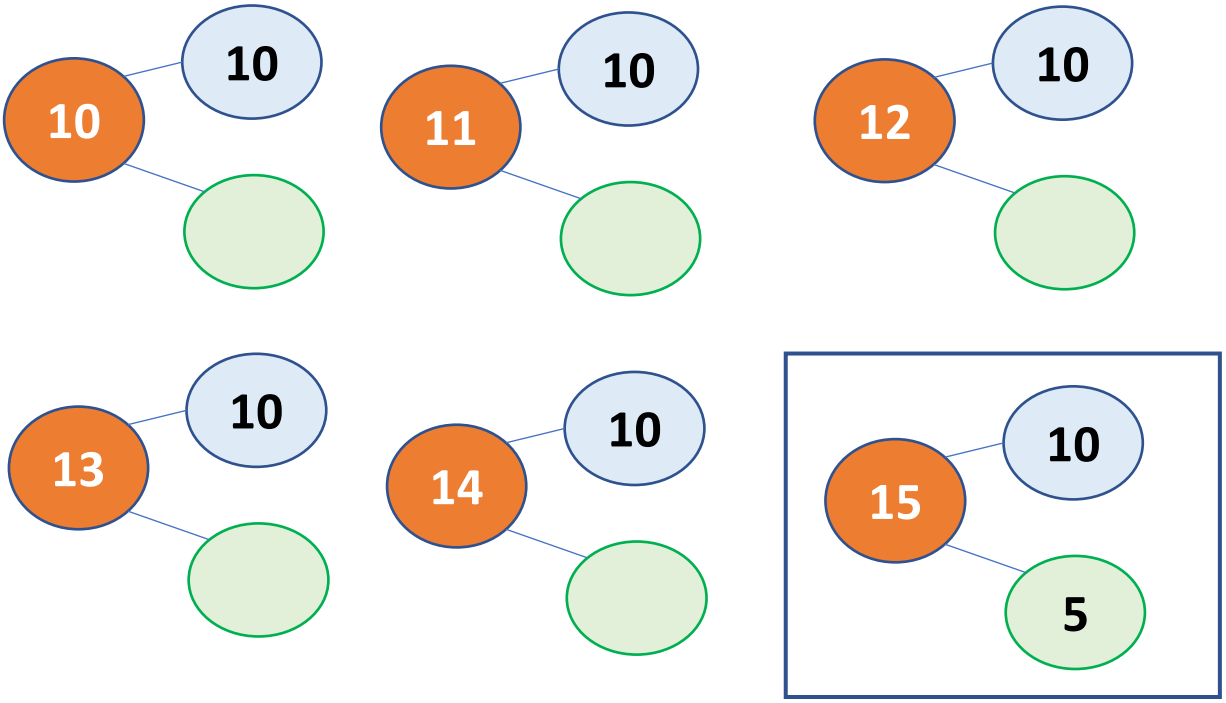

What other numbers make up a given number?

Collect 15 small objects to count. *(stones, beads, leaves, etc.)*

Explore the number bonds using the counters:

Identify the place value of the digits from 10 to 20.

Place Value	Tens	Ones
1	5	

Shows us how many tens the number has.

education above all
التعليم فوق الجميع

Number Names (10 to 15)

Say and trace the number names:

10 ten ten

11 eleven eleven

12 twelve twelve

13 thirteen thirteen

14 fourteen fourteen

15 fifteen fifteen

education above all
التعليم فوق الجميع

My Place Value Machine

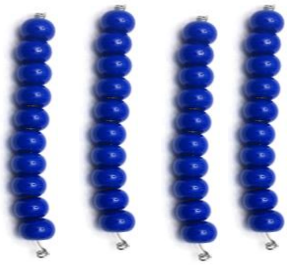

- Put 10 beads or paper balls through a thread.
- Knot it up on either side of the thread to make them stay in place.
- Make 4 such threads.

tens	ones

On paper or the ground, make 2 sections - 'Tens' and 'Ones'.

Represent the numbers 10 to 20 in your place value machine.

18

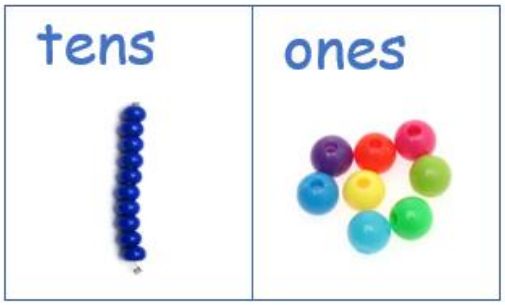

Using the machine, explore the numbers 20 to 25:

Whole Number	Tens	Ones
20	2 *(10 + 10)*	0
21	2	1
22		
23		
24		
25		

Where can you find these numbers around you?

التعليم فوق الجميع | education above all

Number Names (16 to 20)

Say and trace the number names.

16 sixteen sixteen

17 seventeen seventeen

18 eighteen eighteen

19 nineteen nineteen

20 twenty twenty

Can you write the missing numbers?

11 ☐ 13 ☐ 15 ☐ 17

education above all
التعليم فوق الجميع

My Place Value Machine

Represent the numbers 26 to 30 in your place value machine.

26

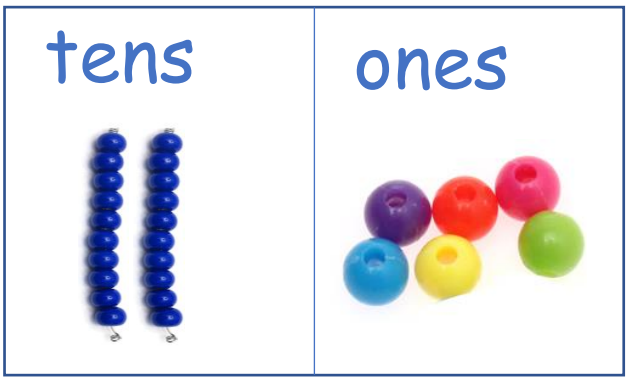

Whole Number	Tens	Ones
26	2	6
27		
28		
29		
30		

Backward Counting Game

- Write the numbers **0 to 30** in a line on the floor.
- Each player should start at '30' and have 1 counter.
- Each player rolls the die and moves backwards that many steps. Say the numbers out loud as you cross them to get to the right number.
- The player that reaches 0 first, wins the game.

30

29

28

...

education above all
التعليم فوق الجميع

Garden of Leaves

Go for walk outside and look around. Do you see any trees or plants? Look at their leaves.

What colour are they? Are they big or small?
Notice how different they are from each other.

If you see any fallen leaves, pick them up and place them in a circle.
Otherwise, you can draw the different types of leaves you see. Do not pluck out leaves from plants.

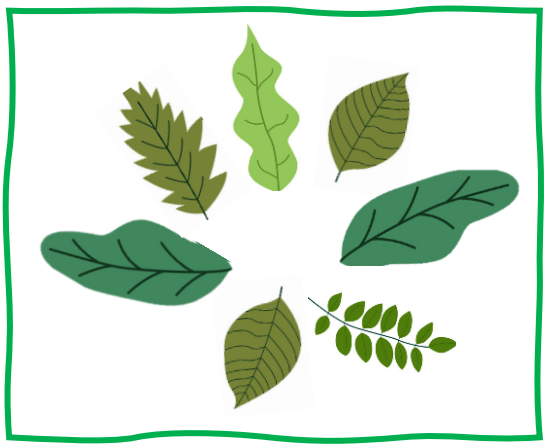

How many leaves did you collect/draw?

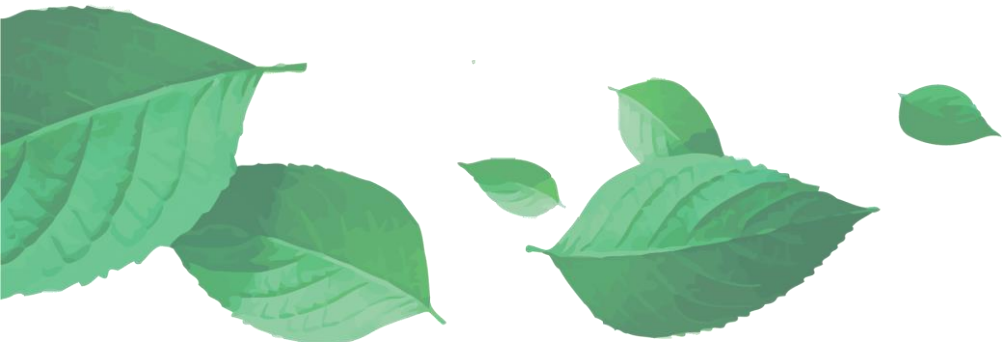

Each plant and tree is different from the other.
Yet they live close to each other.

Can you think of how this is similar to your friends?

education above all
التعليم فوق الجميع

My Place Value Machine

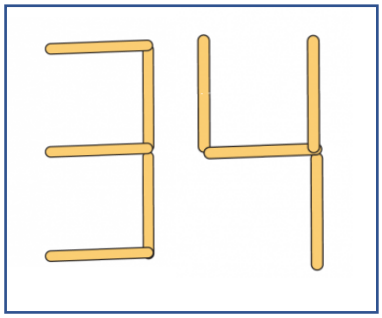

Collect thin sticks so they are easy to break into different sizes. Use those sticks to form the numbers 30-40. You can also use paper strips to create these numbers

Represent the numbers 31 to 40 in your place value machine.

Let's Revise!

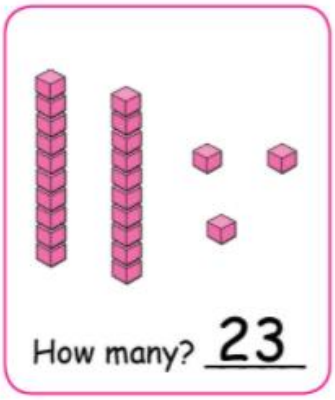

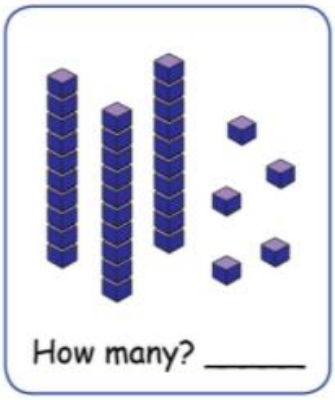

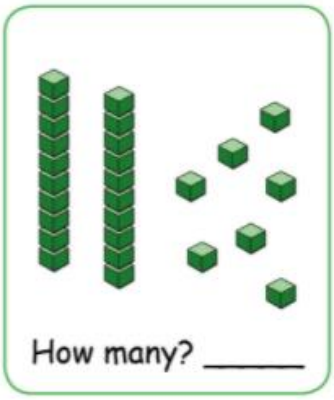

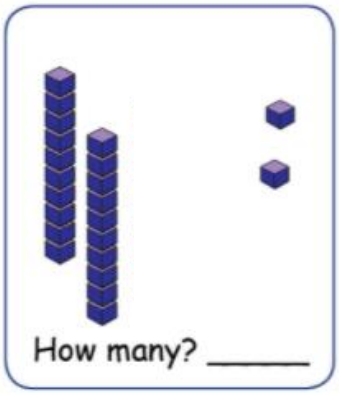

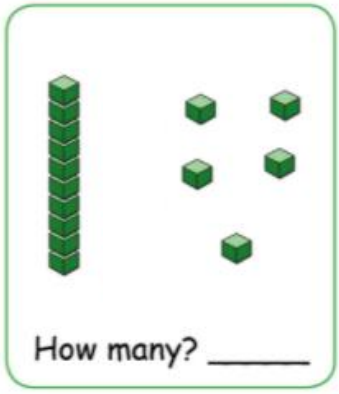

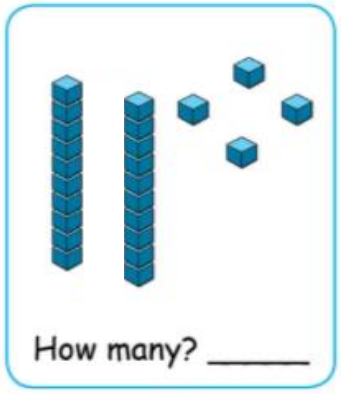

Count and write.

education above all
التعليم فوق الجميع

Math Signs

2 teams of 2 or more players

How to Play

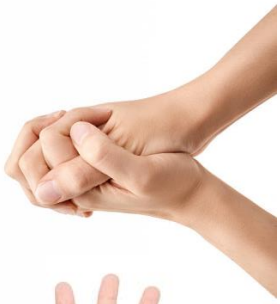

Players will show the **tens** place like this:

Players will show the **ones** place on their fingers:

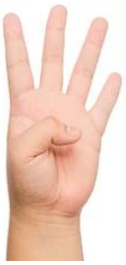

- Team 1 will create a number using the symbols.
- Team 2 will say the number and will earn a point if correct.
- The team with the most points wins.

Example

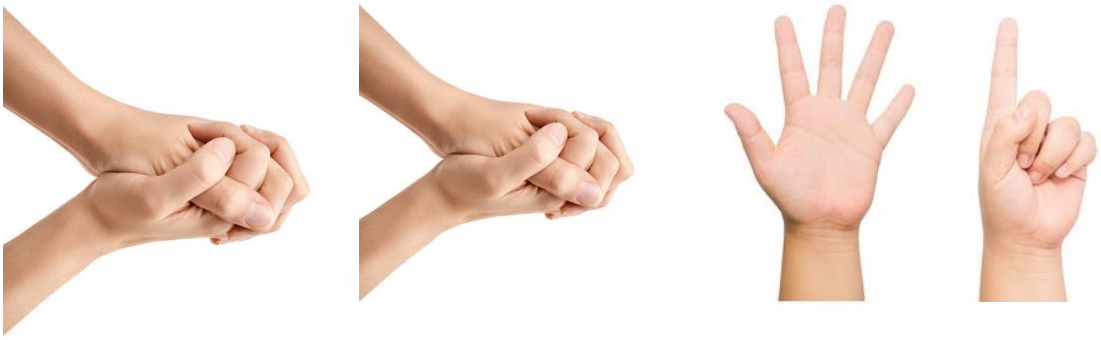

Team 1

Team 2

26!

education above all
التعليم فوق الجميع

My Place Value Machine

Numbers can be represented in different ways.

Words	Twenty-Five	**Picture**
Standard Form	25	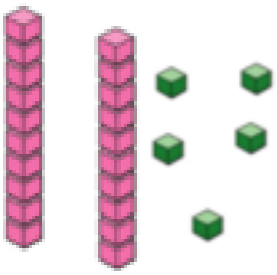
Expanded Form	20 + 5	
Place Value	2 Tens , 5 Ones	

Choose any 5 numbers from 10 to 40 and show them creatively. Share it with your friends.

Examples

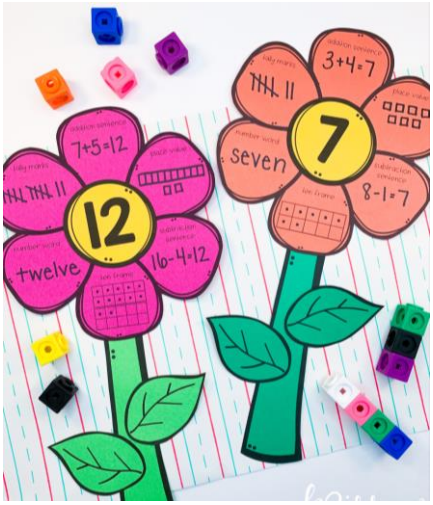

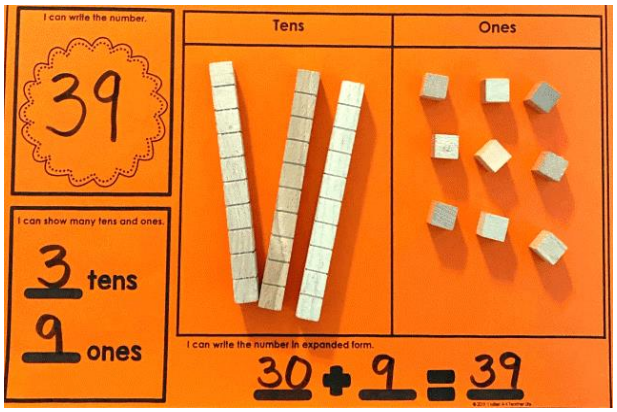

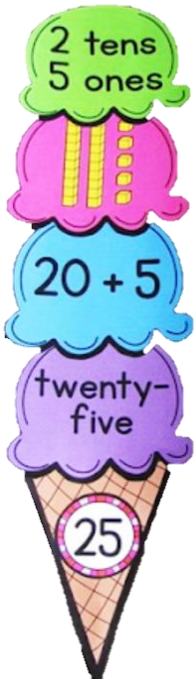

education above all
التعليم فوق الجميع

Many Forms

2 or more players

How to Play

- Each player says a number from 1 to 40 and rolls the die.
- Everyone writes the number based on the die:

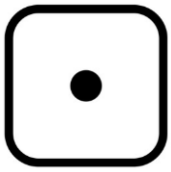
Expanded Form

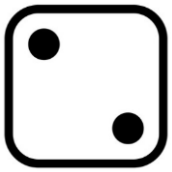
Words

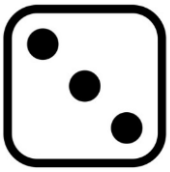
Standard form

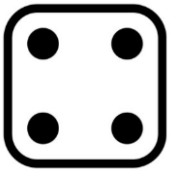
Picture

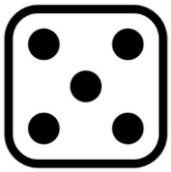
Place Value

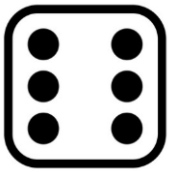
Expanded form

- The first player to do it correctly, earns a point. The player with the most points wins.

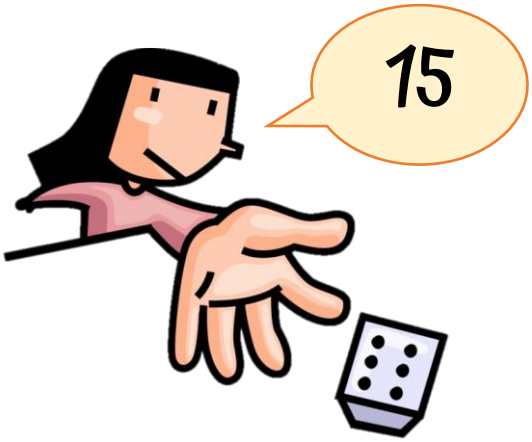

The die shows 6. So, we should show 15 in **expanded form**.

15 = 10 + 5

Weekly Reflection

education above all
التعليم فوق الجميع

Did I enjoy learning this week?

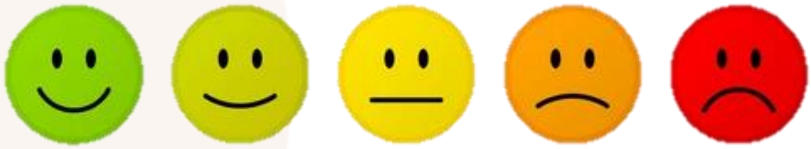

What are some new things I learned?

What did I do well?

What can I do better next week?

If you liked this, go to our IFERB website for hundreds of more such resources. Visit https://resources.educationaboveall.org

Week 3 Overview

education above all
التعليم فوق الجميع

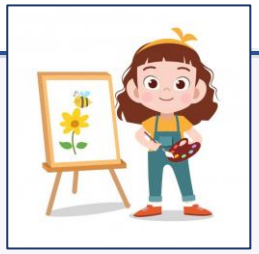

Project

Beauty in Shapes

Explore shapes and measurements.

1 What Shape Are You?

Create shapes using your body!

2 Measurements

Measure objects using digits, handspans and footspans.

3 Sunny Side

Think and draw what makes you happy!

4 Story of a Circle

Bring a circle to life!

5 Story Time

Read about The Shape Family.

Materials Needed

- Paper
- Pencil
- Colours
- Chalk

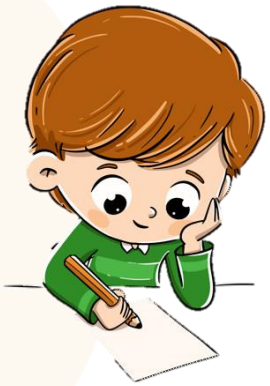

Beauty in Shapes

How do shapes help us make drawings?

What is the difference between 2D and 3D Shapes?

2D Shapes

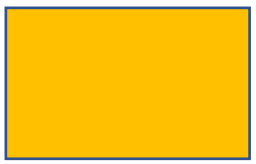

Rectangle

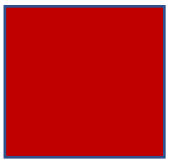

Square

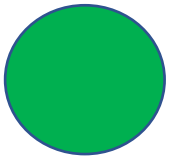

Circle

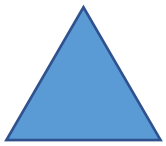

Triangle

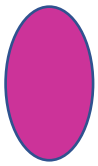

Oval

3D Shapes

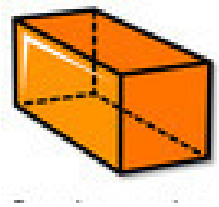

Cuboid

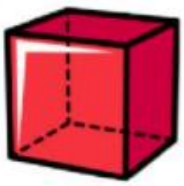

Cube

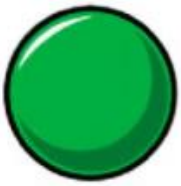

Sphere

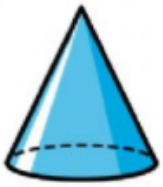

Cone

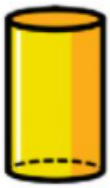

Cylinder

Draw 2 objects at home that look like each shape.

Shape	Object 1	Object 2
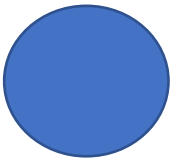	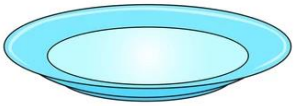	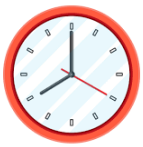

education above all
التعليم فوق الجميع

What Shape Are You?

3 or more players

How to Play

- Whisper one of the shapes to a player.

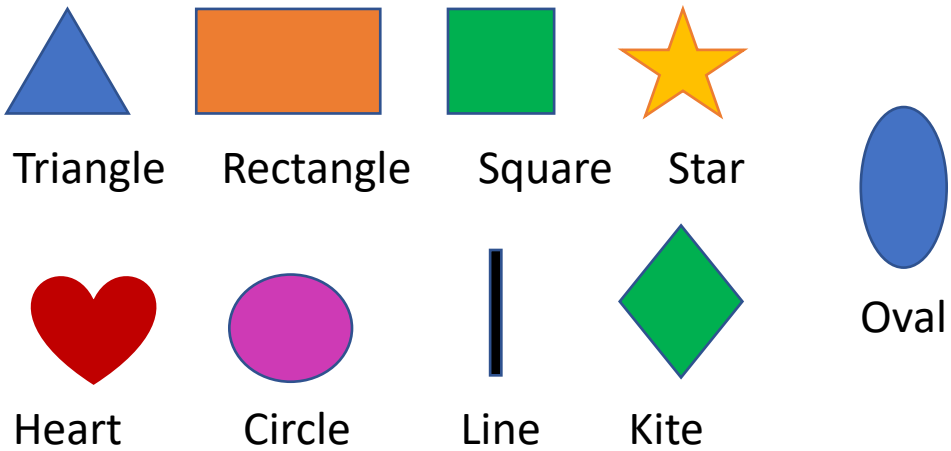

- Player 1 acts out the shape. Others have to guess the shape.

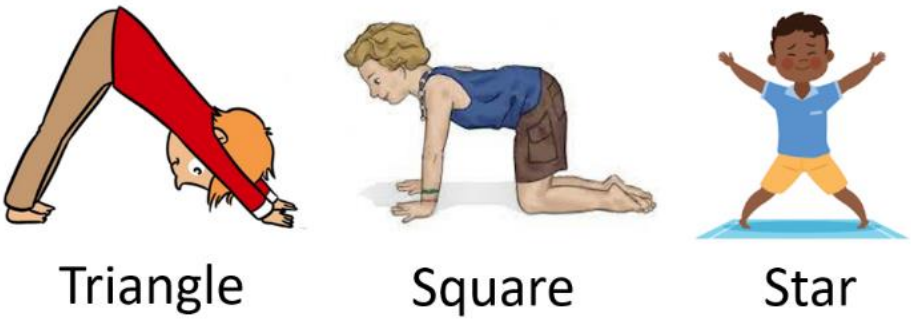

- If the shape is guessed correctly, they earn a point.

The team with the most points wins the game!

education above all
التعليم فوق الجميع

Beauty in Shapes

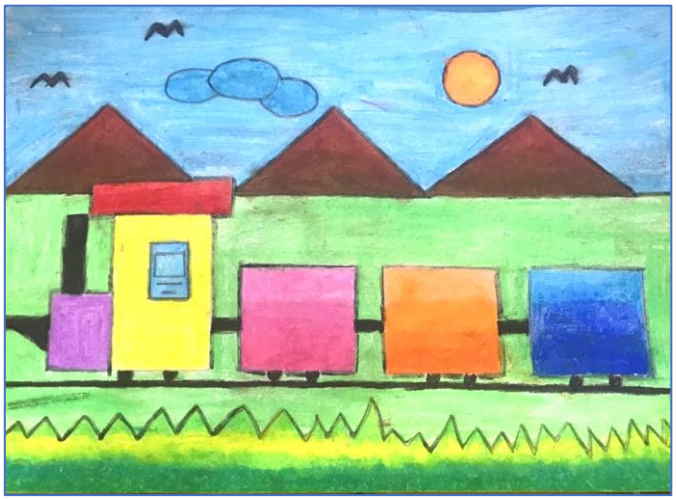

Which shapes do you see in this drawing?

Drawing Activity

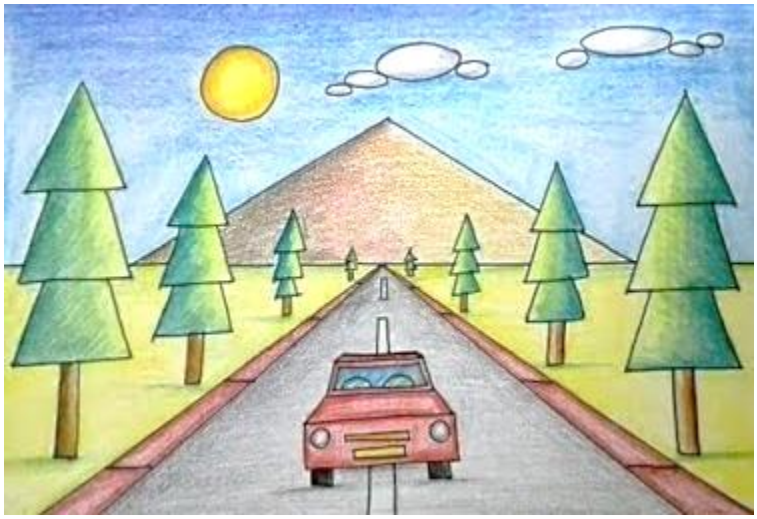

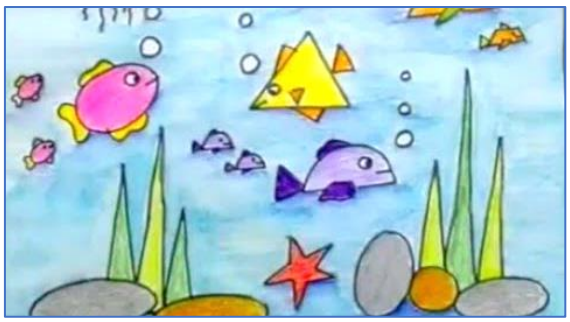

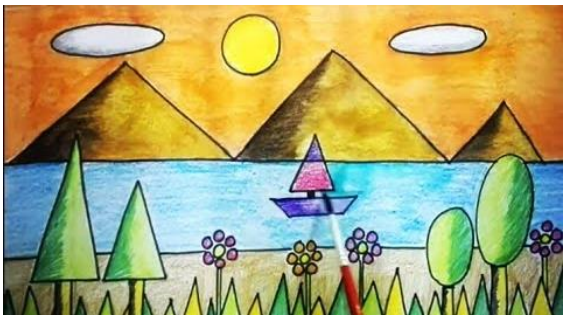

- Choose a place or scene that you want to draw.

- Make a list of the people, objects or animals you want to include in your drawing.
- Draw any 2 of those using shapes.

education above all
التعليم فوق الجميع

Measurements

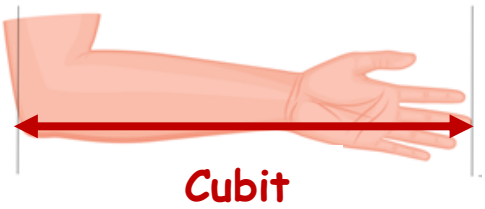

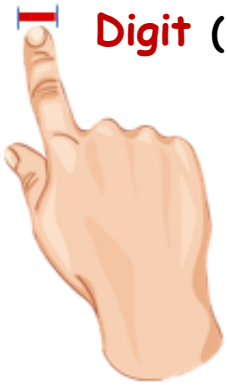

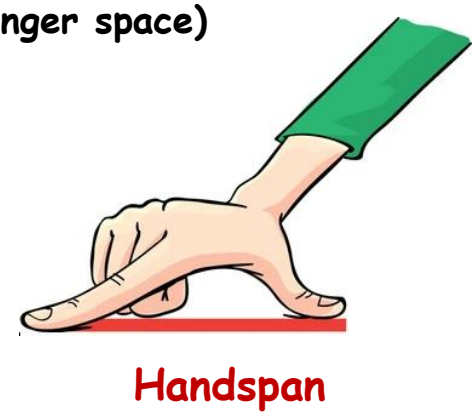

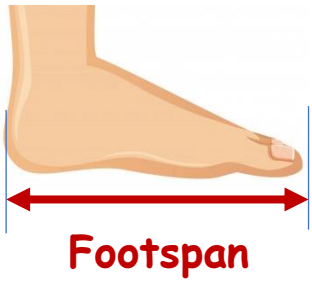

In the olden days, people measured using their bodies. Let's learn 4 ways:

Can you think of other body parts you can use to measure things?

- Explore the relationship between the measurements. *(Eg: 1 handspan equals how many digits?)*
- How many digits is the length of your drawing sheet?

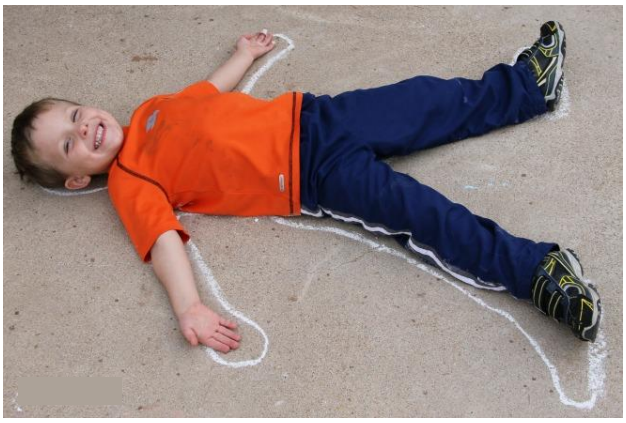

Draw the outline of your or your body.

Measure the following using footspans and cubit:

- Hand Length
- Leg Length
- Full Body Length

education above all
التعليم فوق الجميع

Beauty in Shapes

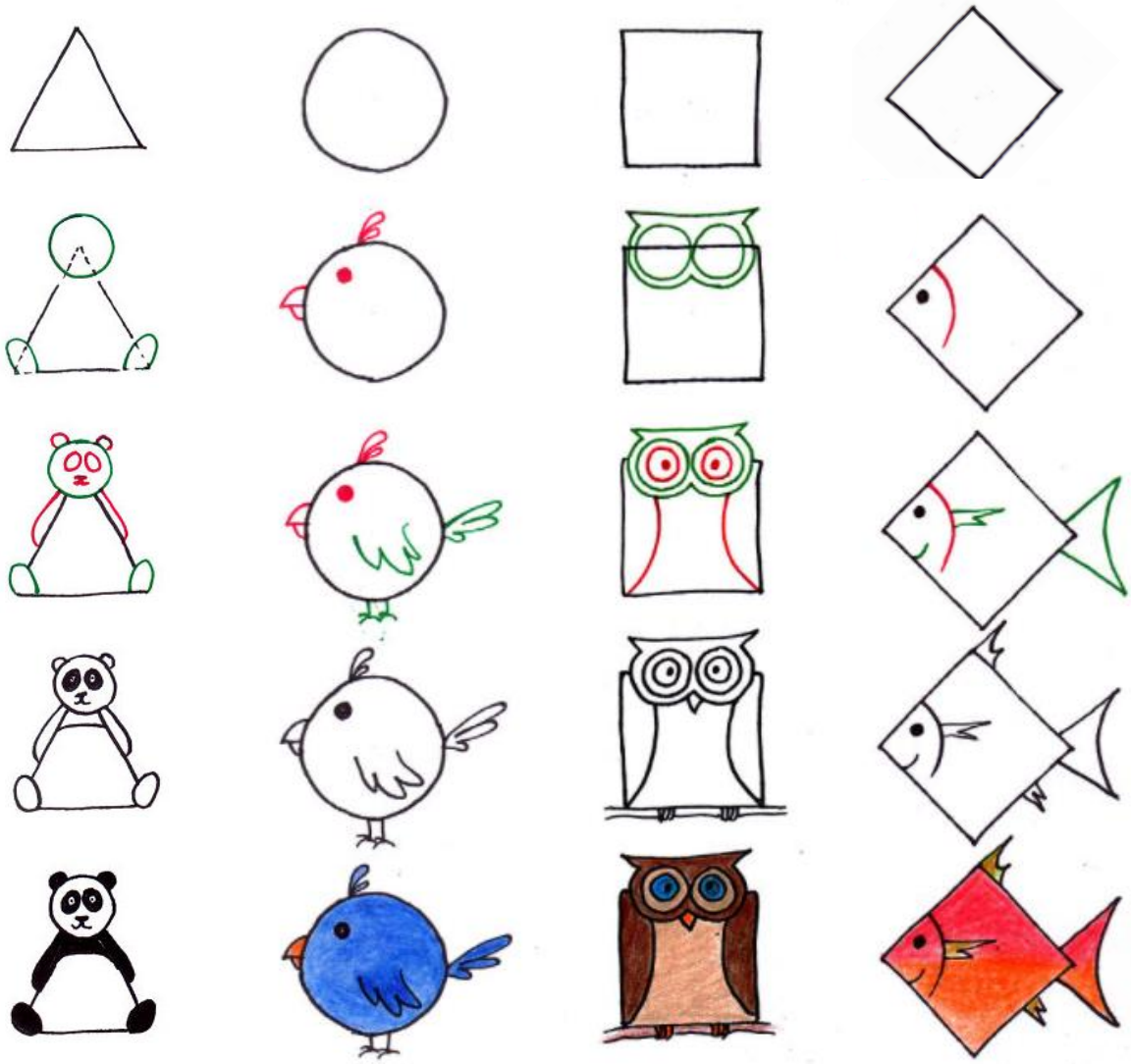

Try drawing these animals using shapes.

Drawing Activity

- Include any animal in your drawing using any shape.
- Why did you choose that animal?
- Explore 3 fun facts about the animal.

education above all
التعليم فوق الجميع

Sunny Side

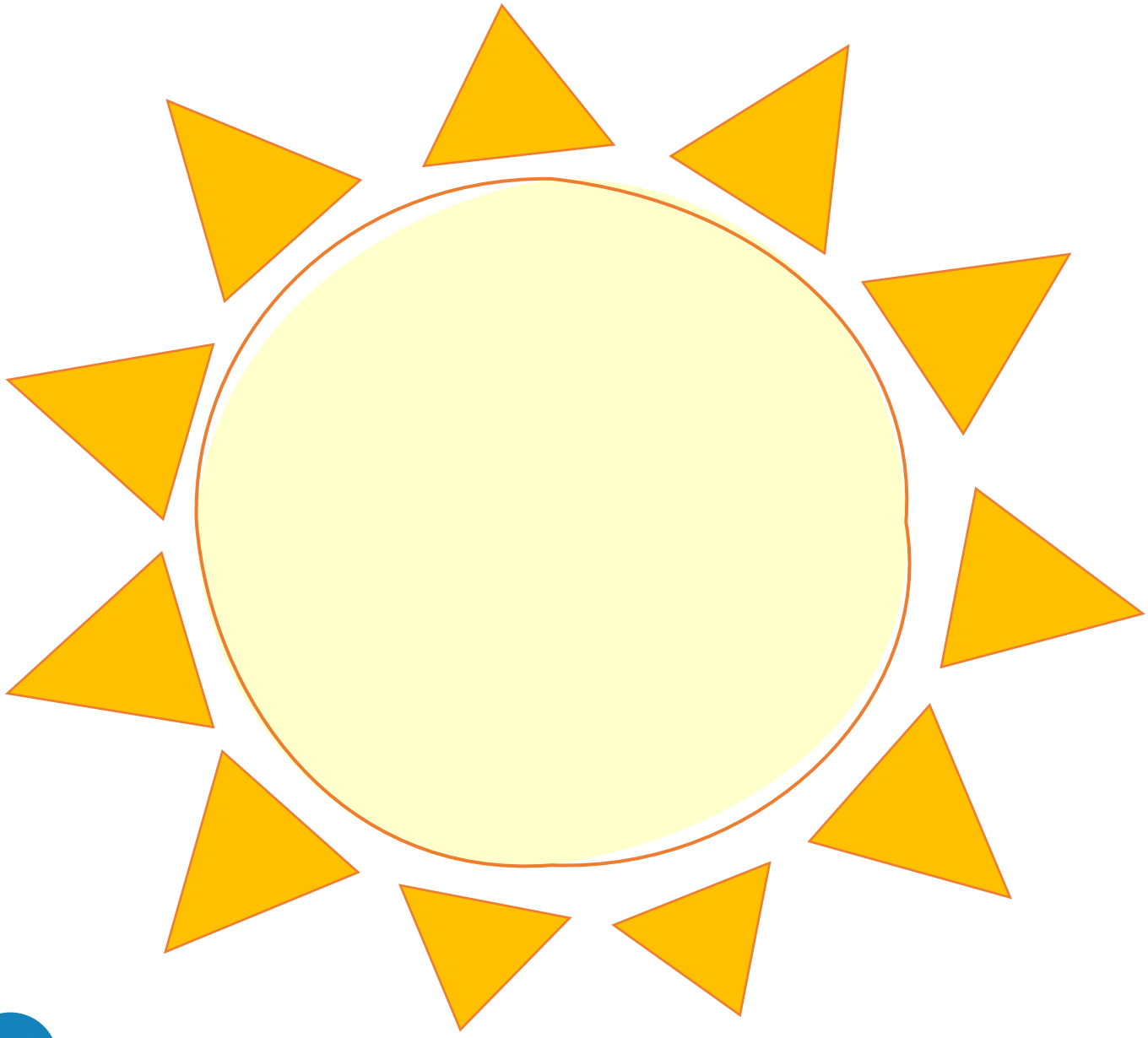

- Take 3 deep breaths.
- Close your eyes. Say all the things that make you **happy.**

Draw what comes to your mind in the sun below.

education above all
التعليم فوق الجميع

Beauty in Shapes

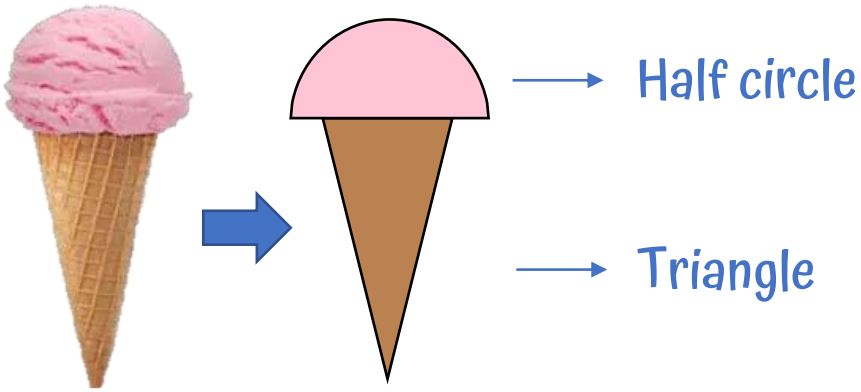

Complete your drawing by adding more details to it.

Some objects have 2 or more shapes put together.
Choose any 3 objects at home and the draw the shapes it is made of.

Let's Revise!

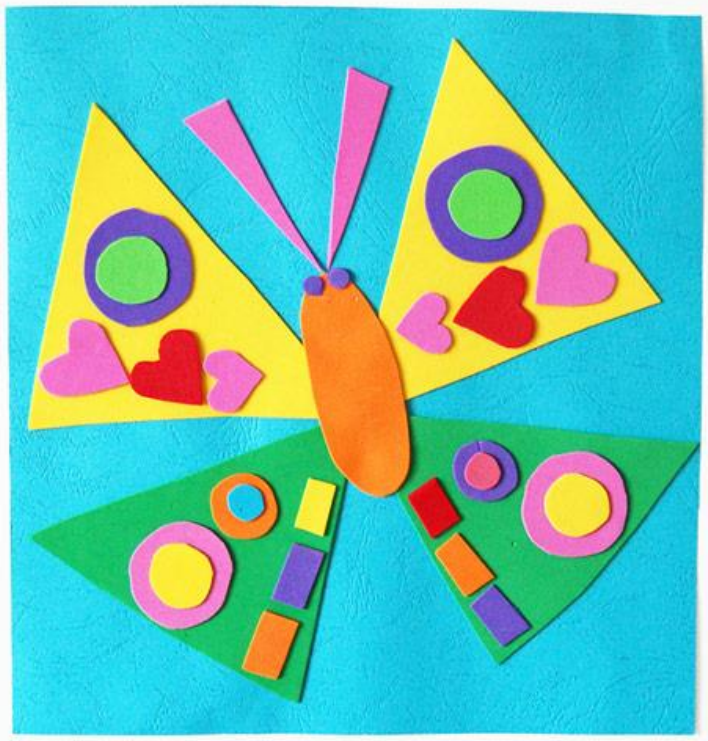

How many of each piece should Rita buy to make this butterfly?

- Triangles
- Rectangles
- Hearts
- Circles
- Ovals

Day 4 Story Of a Circle

education above all
التعليم فوق الجميع

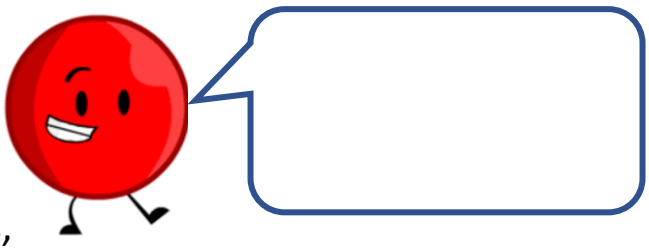

This is your pet circle. How will he introduce himself?

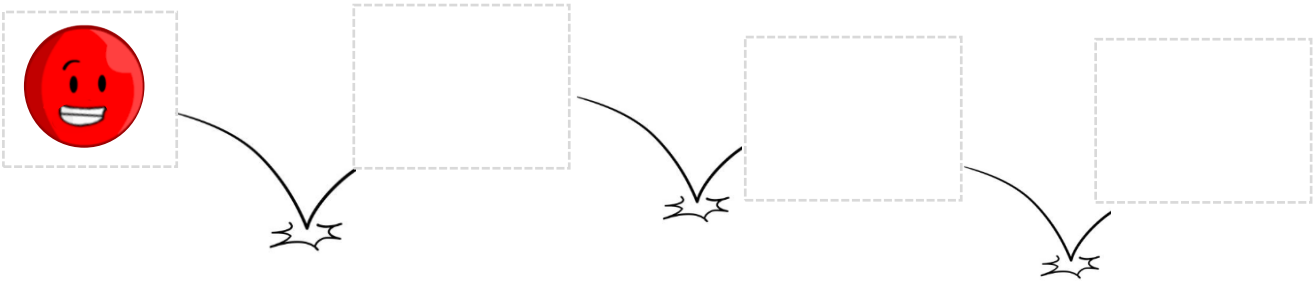

He loves to bounce! Every time he does, he changes his **shape**, **colour**, and **emotion**! Draw it out:

He goes to a park to a park to play. He becomes a ball. He becomes a merry-go-round. **What else can he become in the park?** Draw it!

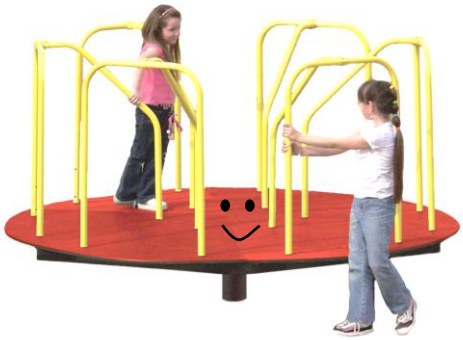

It is time for him to take his family to a shop. He calls 3 of his circle friends and they become **wheels.** Can you draw the vehicle?

The family prepares lunch. Circle wants to help too. He becomes different **circular food** items. Draw 3 of them below:

Aren't circles so useful?

education above all
التعليم فوق الجميع

Beauty in Shapes

Presenting Your Drawing

- Show your final drawing to your friends.
- Explain the shapes you used in the drawing.
- Discuss with your friends and add another shape to your drawing.

How many of each shape can you see in your drawing?

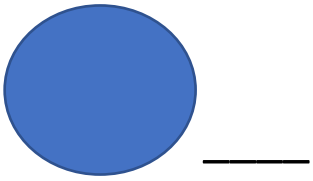
_____

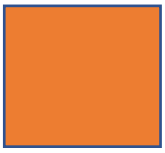
_____

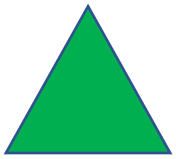
_____

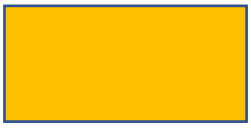
_____

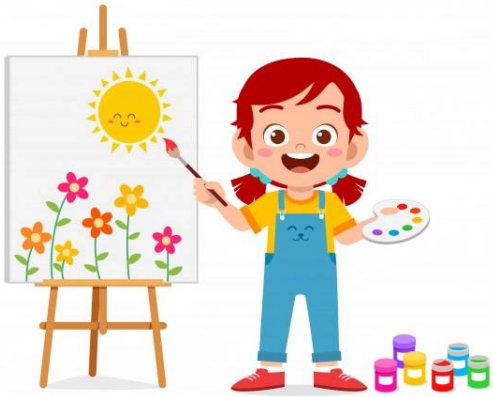

Draw a star for yourself for completing your drawing!

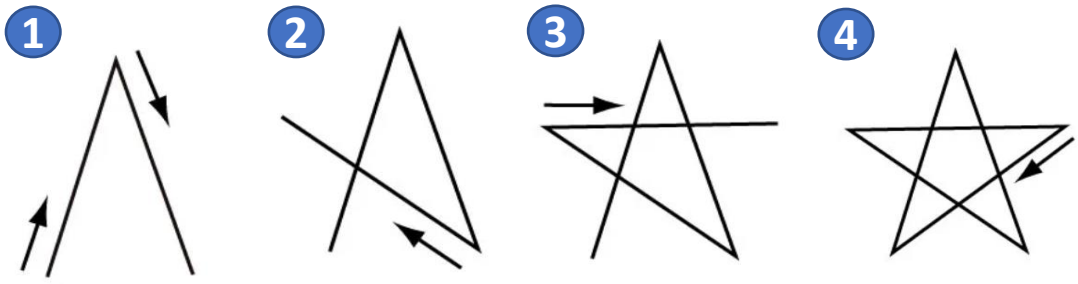

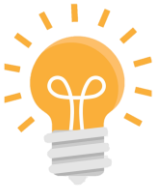

- List the shapes you learnt in this project. What does each shape remind you of?

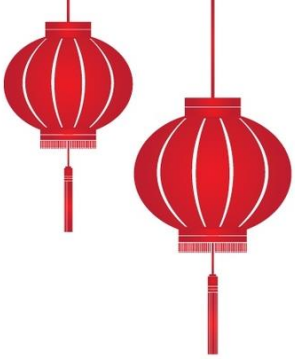

- Which is your favourite shape? Imagine you are that shape and write/draw a story about its life!

التعليم فوق الجميع | education above all

WHO WILL WIN?

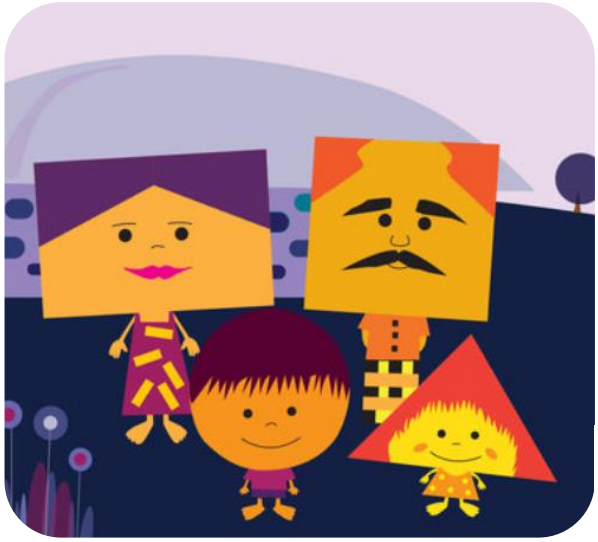

This is the Shapes Family. In their town, there is a Lantern Competition.

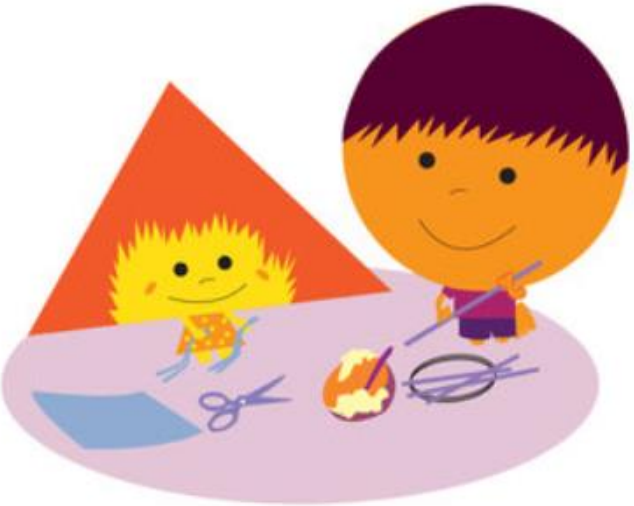

The Shapes are getting ready for it. Circle and his sister Triangle got to work.

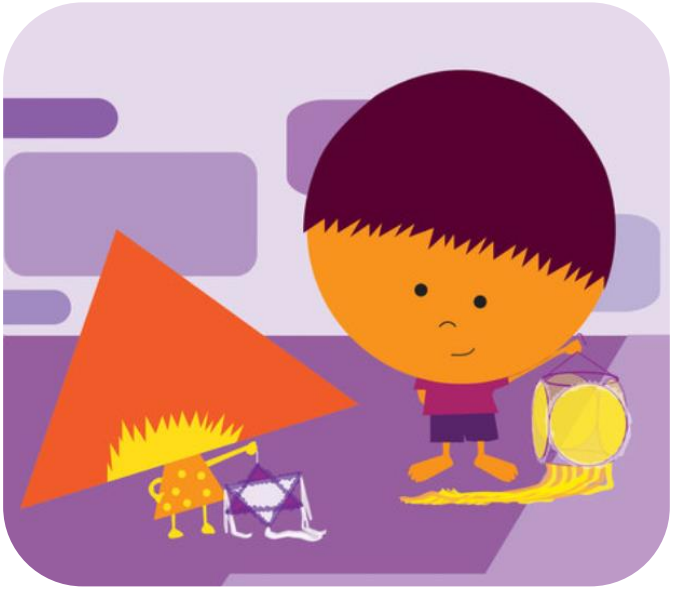

Circle made a lantern with circles.

Triangle made one with triangles.

WHO WILL WIN?

Mr. Square and Mrs. Rectangle said, "Isn't it boring to use the same shapes all the time?"

"Let us try something new!" said Circle.

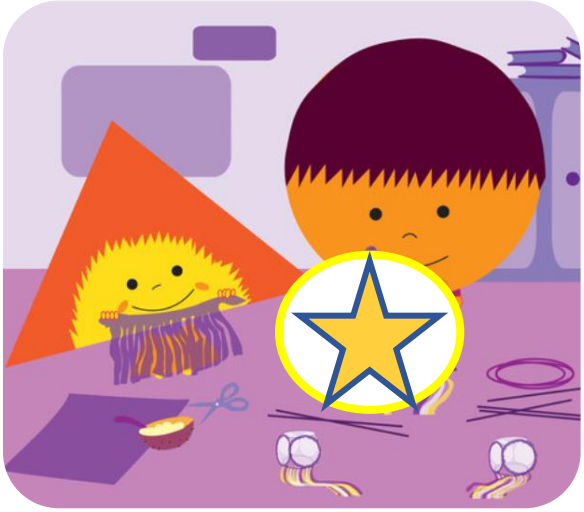

Together, they made a lantern with circles and triangles.

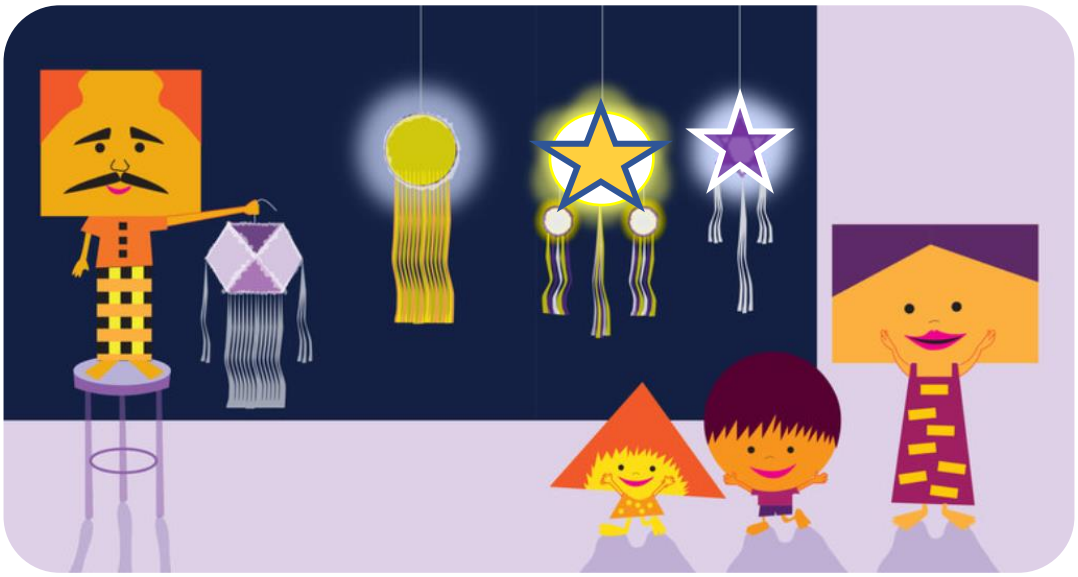

Mr. Square loved the new lanterns. Who do you think won the competition?

- What is the character and setting of the story.
- Draw your own lantern using shapes.

Weekly Reflection

education above all
التعليم فوق الجميع

Did I enjoy learning this week?

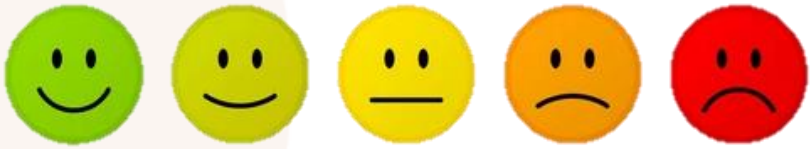

What are some new things I learned?

What did I do well?

What can I do better next week?

If you liked this, go to our IFERB website for hundreds of more such resources. Visit https://resources.educationaboveall.org

Week 4 Overview

education above all
التعليم فوق الجميع

Project

Patterns Everywhere

Explore patterns around you.

Story Time

Explore patterns with Paul, the Pattern Detective.

5

Shape Patterns

Explore patterns with different shapes.

4

Free Flow

Create shapes and patterns with your hands.

3

My Habits

Observe patterns in your daily actions and behaviour.

1

2

Complete the Pattern

Observe and continue different patterns.

Materials Needed

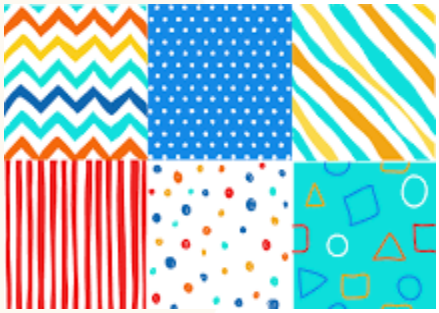

- Paper
- Pencil

Patterns Everywhere

How can patterns help us understand the world?

Patterns are things, numbers, or shapes that repeat.

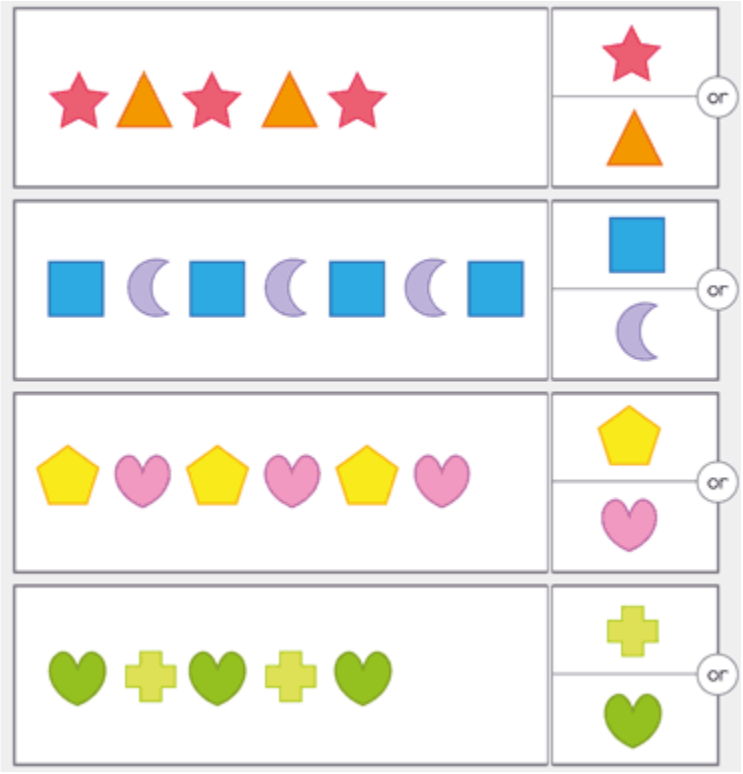

Circle what will come next in these patterns.

Draw 3 other patterns you see around you.

Patterns Around Us

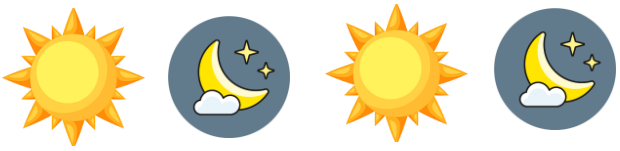

Days and nights repeat and happen regularly as a pattern.

Observe the sky. Do you see patterns in the clouds?

What are some other patterns you see around you?

Day 1 Activity

education above all
التعليم فوق الجميع

My Habits

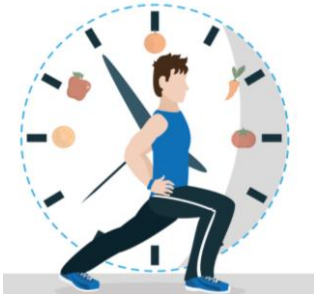

Let us observe patterns in our daily actions. Fill the table below.

(Add your own questions too.)

✓ I did ✗ I didn't

Question	Day 1	Day 2	Day 3	Day 4	Day 5
Did I wake up early?					
Did I get angry?					

Continue tracking your habits over the next 2 weeks.

After each week, list 2 observations this way:

"When I _____, then _____ happened."

(Example: "When I didn't sleep well, then I woke up irritated.")

Are there "good" or "bad" habits?

education above all
التعليم فوق الجميع

Patterns Everywhere

Patterns in Nature

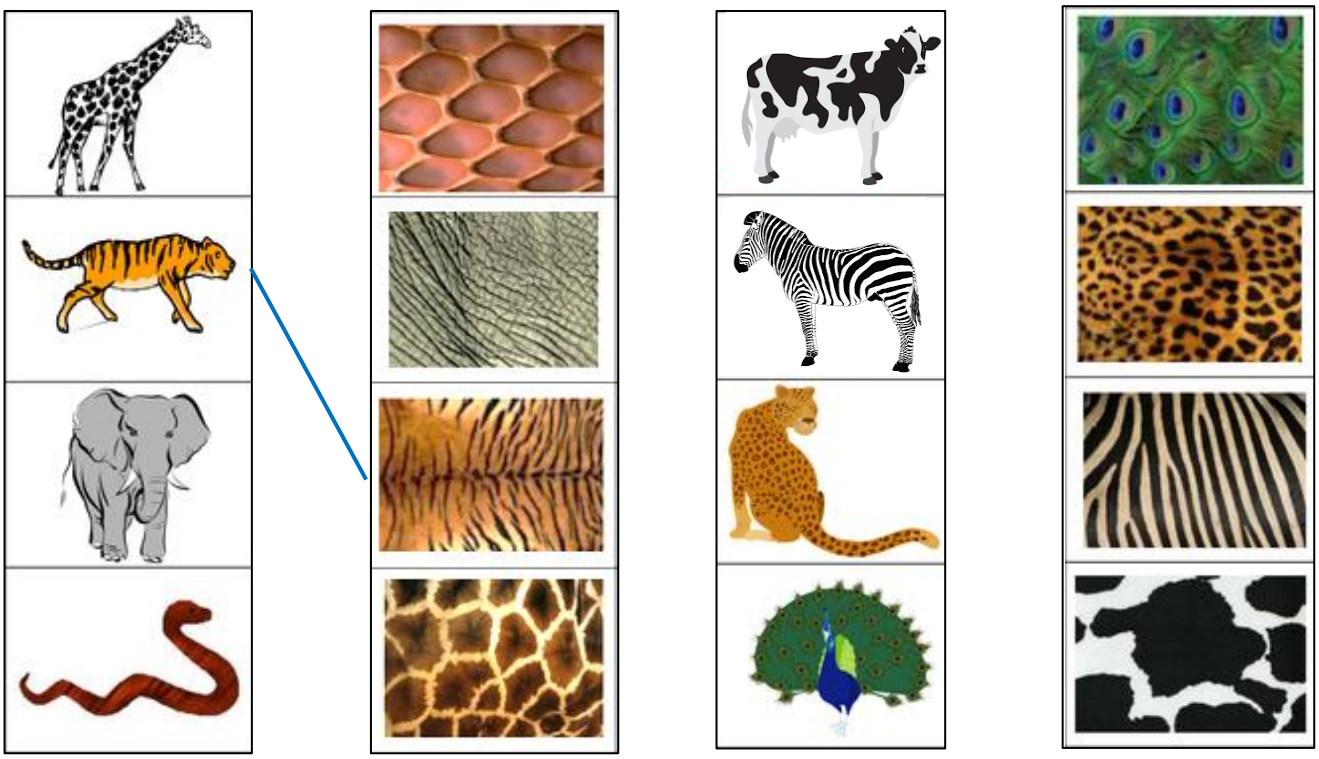

Name and match the animal with the pattern on their skin.

Find 3 patterns in nature and draw them.

Patterns in our Clothes

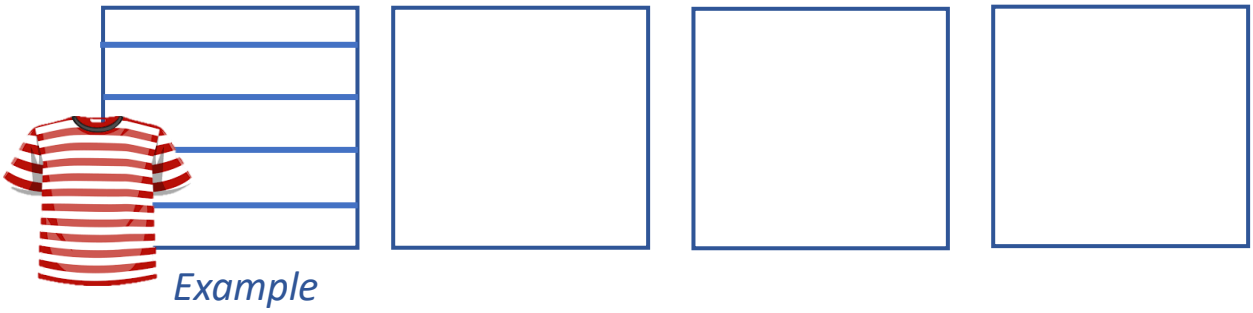

Observe the shapes and designs that repeat in your clothes or other objects at home.Draw at least three such patterns in the boxes below.

education above all
التعليم فوق الجميع

Complete the Pattern

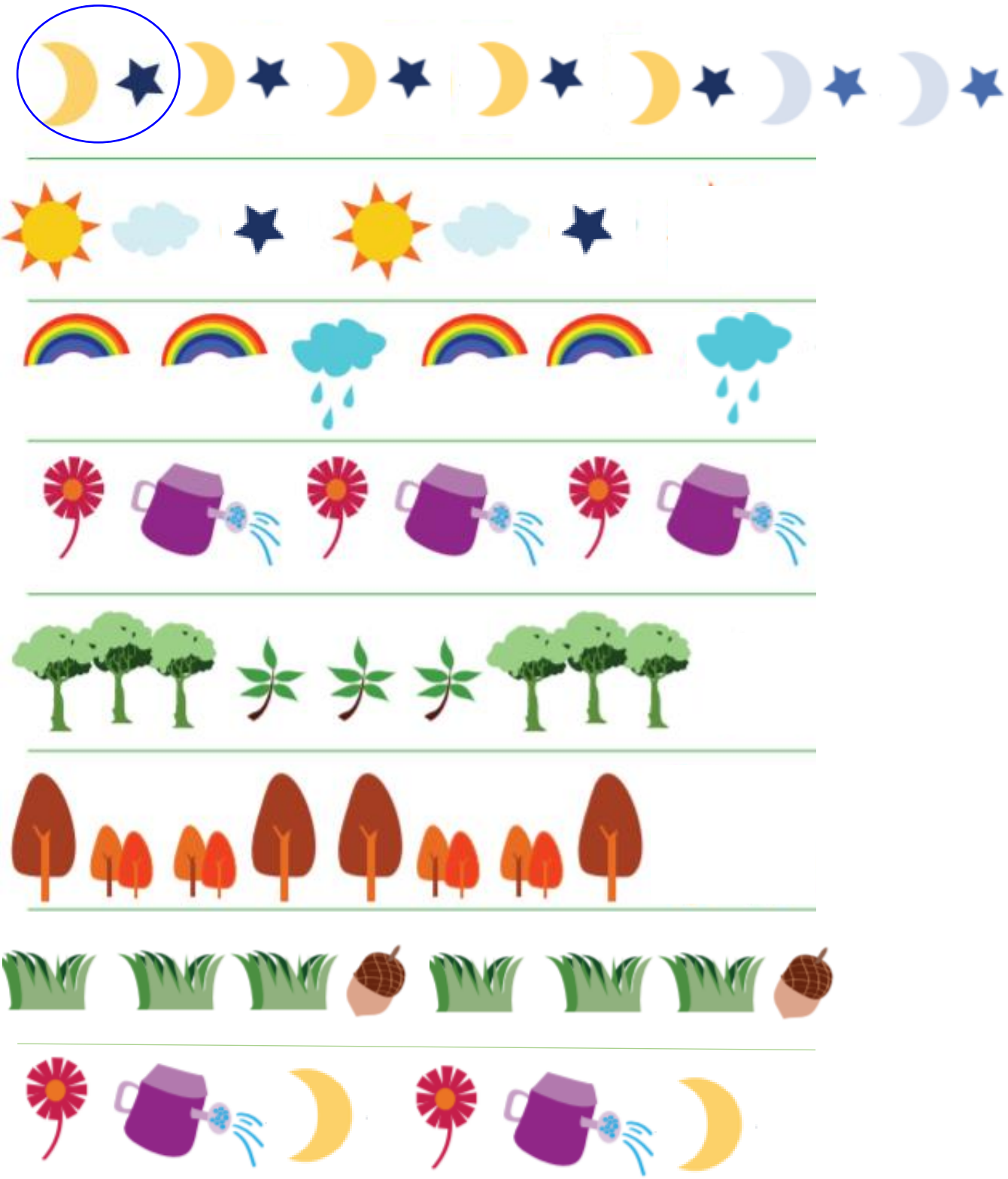

Circle the repeating item and continue the pattern 2 more times. One has been done for you.

education above all
التعليم فوق الجميع

Patterns Everywhere

Patterns in Music

Which is your favourite song? Sing it out loud!
Can you identify a pattern in it?

Let's make music based on the code!

A	B	C	D
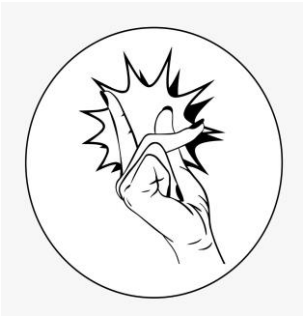	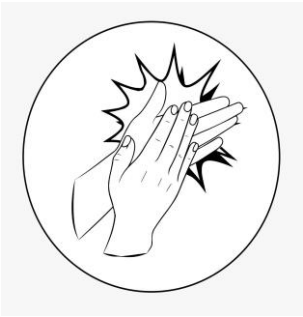	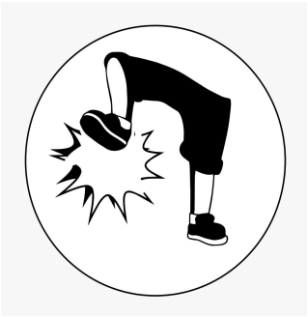	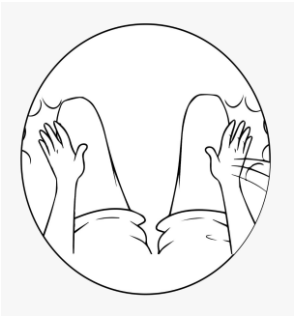
Snap your fingers.	*Clap your hands.*	*Stomp your feet.*	*Tap your thighs.*

Try these patterns!

C A

D D C

A B B D

B B D A A

A A C C B B

A B B C C D D

Create your own code and music pattern.

التعليم فوق الجميع | education above all

FREE FLOW

Scribble freely inside these boxes.

with your left hand

with your right hand

Do you observe any pattern?

DREAM a DREAM

education above all
التعليم فوق الجميع

Patterns Everywhere

Make a pattern with any 3 items in your home.

Example:

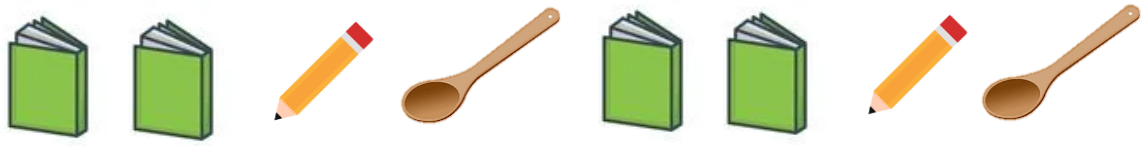

What comes next in these letter patterns?

A B A B A B _____ , _____ , _____, _____

K L L K L L K L L _____ , _____ , _____

P P Q P P Q _____ , _____ , _____, _____

What comes next in these number patterns?

1 0 1 0 1 0 1 _____ , _____ , _____, _____

2 3 5 2 3 5 _____ , _____ , _____, _____

5 5 9 2 5 5 9 2 _____ , _____ , _____, _____

Make your own number, letter, and shapes patterns.
Challenge your friends to complete it!

التعليم فوق الجميع | education above all

Shape Patterns

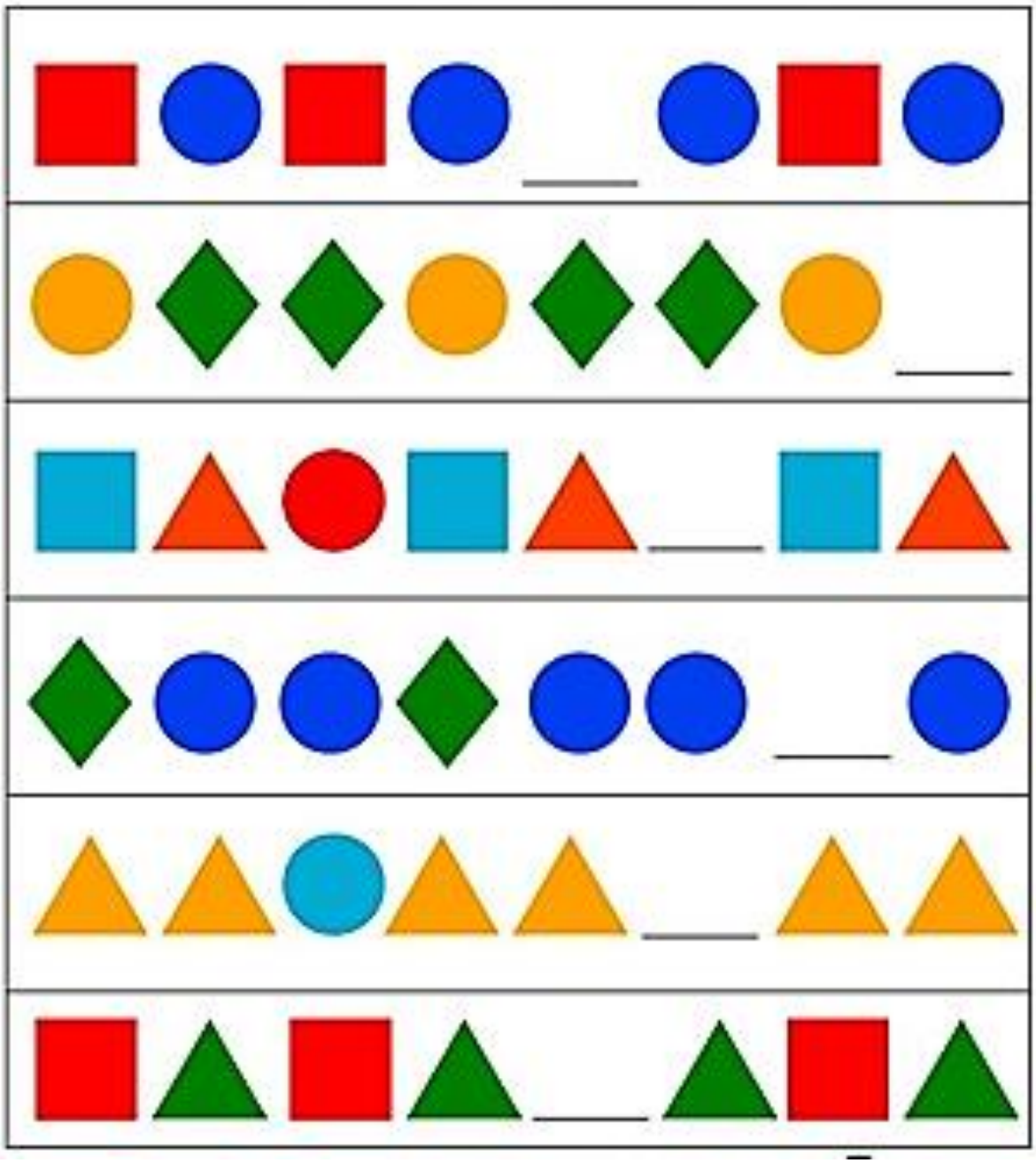

Draw the missing shapes in the following patterns

Create a pattern using 2 shapes.

education above all
التعليم فوق الجميع

Patterns Everywhere

Exercise Patterns

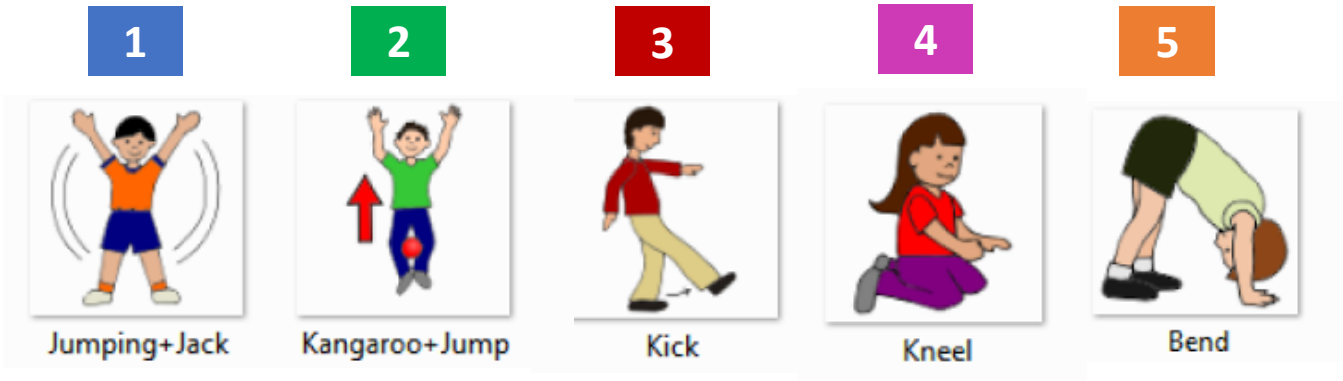

Give a number code to 5 different body movements. Example:

Make 3 of your own exercise patterns! Example:

Repeat each pattern **4 times**.

4 5 4 5 . . .

3 3 2 3 3 2 . . .

1 2 4 1 2 4 . . .

Teach the exercise patterns to your friends!

Dance Pattern

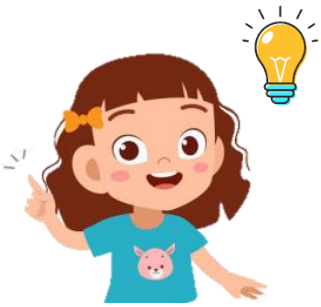

Select a song to dance to. Create a code for different steps and make your own pattern. Teach the dance to your friends!

- Did they enjoy the exercise and dance?
- Were they able to follow the pattern?
- Are patterns important in our lives? Why or why not?

التعليم فوق الجميع | education above all

Paul, The Pattern Detective

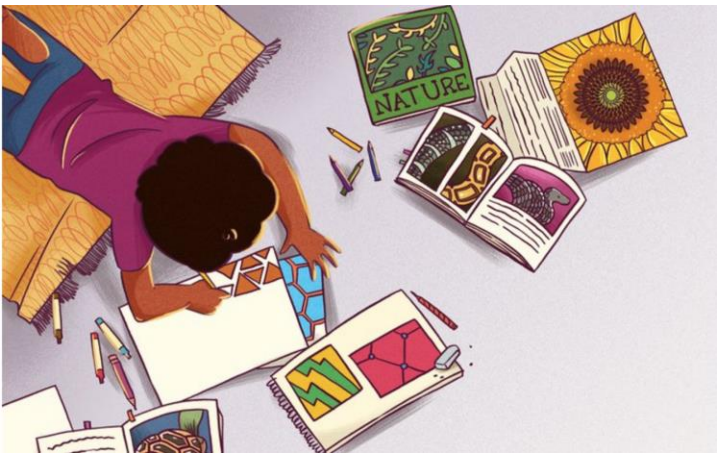

Paul loves searching for patterns. "I am going to be a pattern detective today! Let's find patterns!" said Paul.

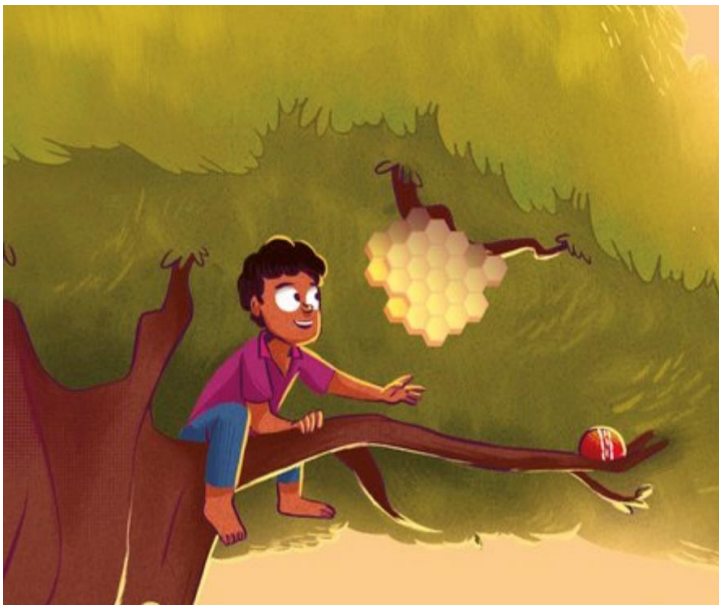

Paul found a pattern hanging on the tree. It is called a hive and bees live in it. It is made up of many hexagons stuck to each other. A hexagon is a shape with 6 sides.

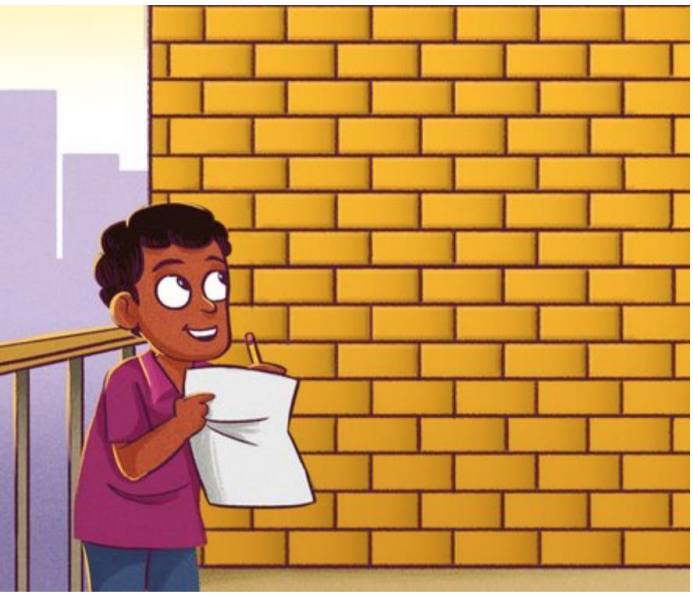

Before going inside the house, he notices that the bricks of house make a pattern.

The bricks are brown, and in the shape of a _____.
It has _____ sides.

PRATHAM BOOKS storyweaver

Paul, The Pattern Detective

التعليم فوق الجميع | education above all

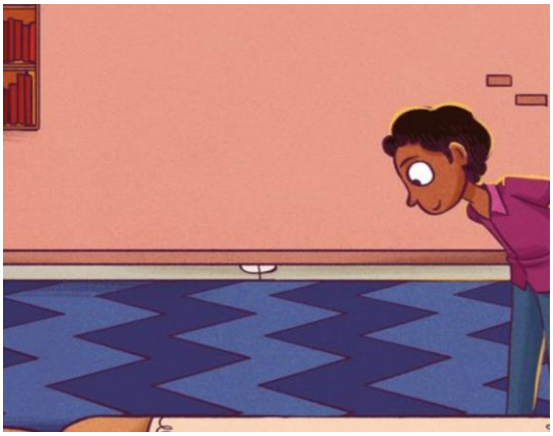

Inside the house, Paul saw a pattern on the carpet.

The carpet's colour is blue.

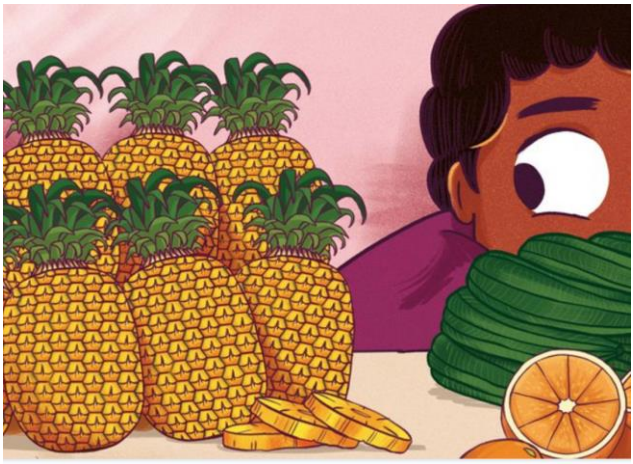

He went to the kitchen and saw a pattern on the table.

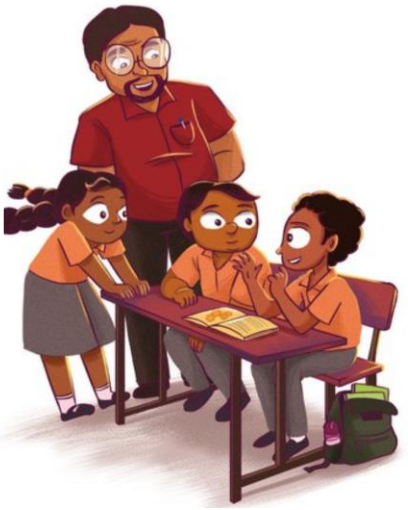

"What is this fruit?" Paul asked his Mom. "It is a _____," she said. "It is _____ in colour."

The next day at school, he told his friends all about the patterns he found.

"Join me today! Let's all be pattern detectives!" said Paul.

- Where did Paul see patterns?
- Where do you see patterns around you?
- Draw your favourite pattern.

Weekly Reflection

education above all
التعليم فوق الجميع

Did I enjoy learning this week?

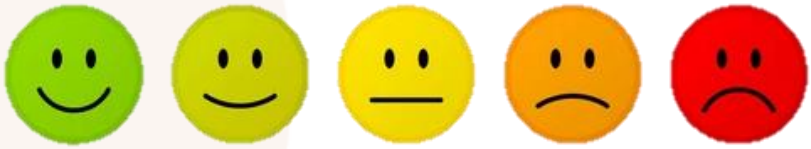

What are some new things I learned?

What did I do well?

What can I do better next week?

If you liked this, go to our IFERB website for hundreds of more such resources. Visit https://resources.educationaboveall.org

CERTIFICATE OF COMPLETION

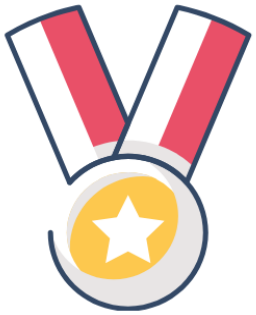

This certificate is awarded to

_____

for the successful completion of the **Numeracy** workbook.

التعليم فوق الجميع | education above all

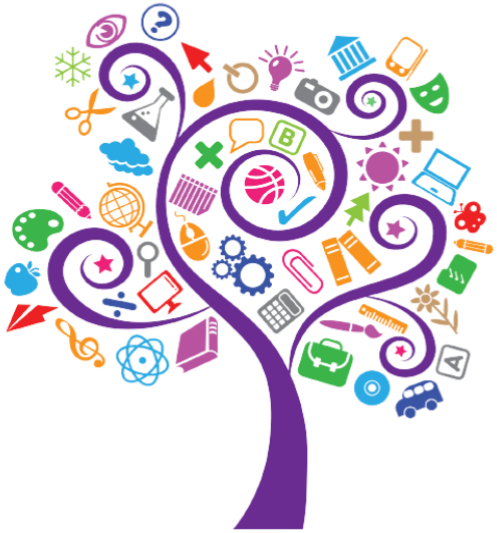

_____

Facilitator

Attributions

This Learning Package is licensed under a Creative Commons Attribution-NonCommercial-ShareAlike 4.0 International License.

Pg. 39, 40: Who Will Win? (English), Written by Alisha Berger Illustrated by Manavee Chadrasena, Re-levelled by EAA, published by Pratham Books (© Pratham Books, 2006) under a CC BY 4.0 license on StoryWeaver.

Pg. 9, 23, 35, 48: These activites were designed by Dream A Dream, India.

Pg. 52, 53: Pranav, The Pattern Detective (English), Written by Aditya Swaminathan Illustrated by Jemma Jose, Re-levelled and re-named by EAA, published by Pratham Books (© Pratham Books, 2006) under a CC BY 4.0 license on StoryWeaver.

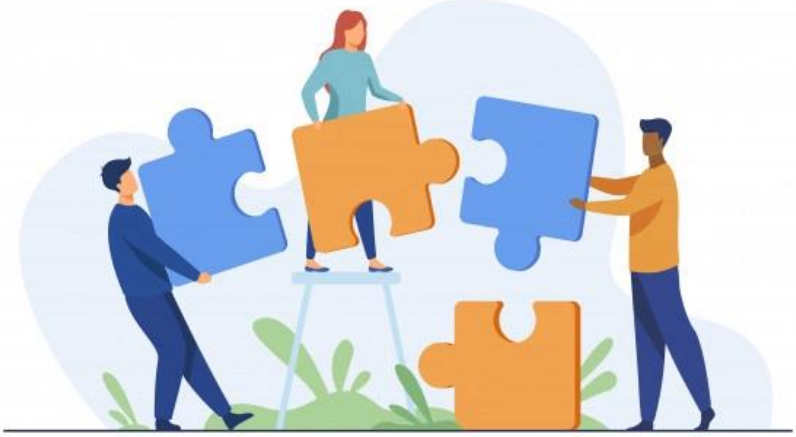