Let's Count! (Level 0)

Assessment Questions

My Jellyfish

1. Write the following numbers in numeric form: Three, Six, Eight.
2. Circle the correct number:
   a. Five (4, 8, 5)
   b. Seven (3, 7, 9)
   c. Ten (10, 1, 2)
3. True or false:
   a. Seven in numeric form is 9
   b. Two in numeric form is 2
   c. Three in numeric form is 5
4. Draw 4 sticks. (Note: learners can draw lines or any other shape that is easier to draw)
5. Draw 7 circles.
6. Draw 9 sticks.
7.

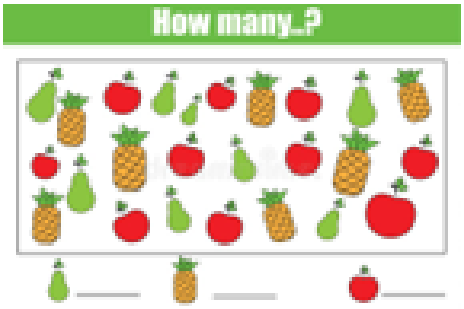

Count and write how many of each fruit is in the picture:

8.

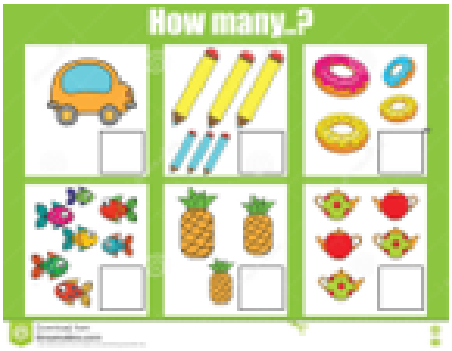

Count and write how many of each item is in the picture:

My Lovely Bird

1. Write The following numbers in numeric form:
    a. Eleven
    b. Sixteen
    c. Nineteen
    d. 9 is between 8 and _____
2. Circle the correct number
    a. Twelve (14,11,12)
    b. Eighteen (13,18,15)
    c. Fourteen (12,16,14)
3. True or false
    a. Thirteen in numeric form is 16
    b. Nineteen in numeric form is 19
4. What number comes before
    a. 8
    b. 11
    c. 6
    d. 18
5. What number comes after
    a. 9
    b. 14
    c. 5
    d. 17
6. True or false
    a. 7 comes after 5
    b. 13 comes before 14
    c. 8 comes after 7
    d. 15 is between 14 and 17
7. Draw a number line to represent numbers from:
    a. 1 to 10
    b. 1 to 20
8. Count:
    a. Forward starting from 14 and ending at 20
    b. Backward starting from 12 and ending at 5

9. Draw 12 circles.
10. Fill in the blanks
    a. 12, 13, ..., ..., 16, ...
    b. ....., 9, 10, ...,....., 13
    c. 17, 16, ...,....., 13, ..., ...
    d. 13, ..., ..., 10, ..., 8
11. How many fingers do you have?
12. Count backward starting from 12 and ending at 5.

My Cute Cat

1. Write The following numbers in numeric form:
    a. Twenty-one
    b. Twenty-six
    c. Thirty
2. Circle the correct number:
    a. Twenty-five (25, 52, 15)
    b. Twenty-seven (72, 27, 17)
    c. Twenty-one (12, 21, 22)
3.

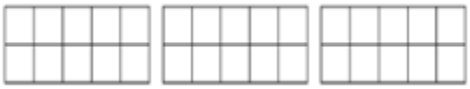

Draw 27 dots on the ten-frames

4. What number comes before:
    a. 23
    b. 27
    c. 29
    d. 30
5. What number comes after:
    a. 24
    b. 26
    c. 28
    d. 29
6.

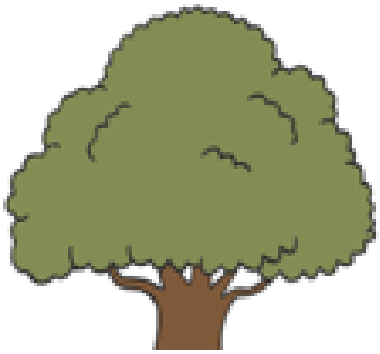

Draw 22 apples

7.

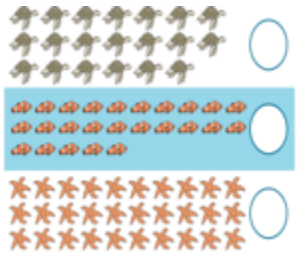

Write how many items there are in the circle

8. Count:
    a. Forward starting from 21 and ending at 26
    b. Backward starting from 30 and ending at 25
9. Arrange the numbers from smallest to biggest: 27, 30, 22, 24, 21
10. Draw 24 fish swimming in the ocean

My Peacock

1. Write The following numbers in numeric form:
    a. Thirty-two
    b. Thirty-seven
    c. Forty
2. Circle the correct number:
    a. Thirty-one (13, 23, 31)
    b. Thirty-eight (83, 80, 38)
    c. Thirty-nine (29, 39, 93)
3.

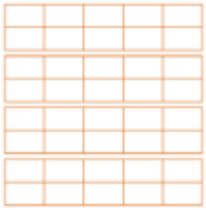

Shade 35 boxes

4. What number comes before:
   a. 33
   b. 37
   c. 39
   d. 40
5. What number comes after:
   a. 32
   b. 34
   c. 38
   d. 39
6. Draw 40 bubbles
7.

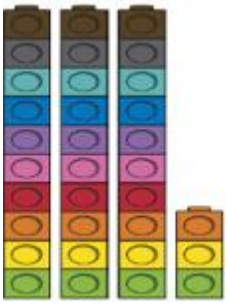

Count the cubes

8. Count:
   a. Forward starting from 31 and ending at 36
   b. Backward starting from 40 and ending at 35
9. Arrange the numbers from smallest to biggest: 37, 40, 32, 34, 31.
10. Fill in the blanks
    a. 32, 33, ..., ..., 36, ...
    b. ....., 20, 21, ...,....., 24
    c. 40, ..., ..., 37, ..., 35.

Bonding with Numbers

1. Which of the following are number bonds for the number '5'?
   a. (2, 3)
   b. (4, 4)
   c. (4, 1)
   d. (2, 5)
2.

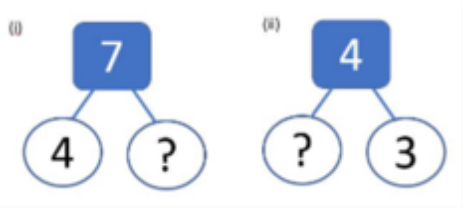

Identify the missing numbers in the number bonds given below.

3. Create five number bonds for the number 8.
4. Categorize the following words as 'Whole' or 'Part' in the table below: Screen, Leaves, Arm, Sleeve, Tree, Shirt, Body, T.V (One has been done for you.)

Whole	Part
Phone	Screen

5. You had 6 oranges. You gave 3 oranges to your mother. How many oranges do you have to give to your brother?
6.

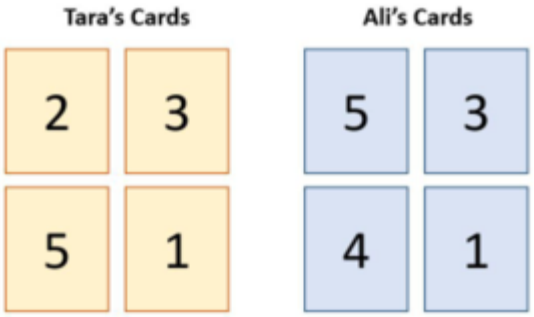

Tara and Ali created a game. Four cards are given to each player. The player who has two cards that add up to make the number 9 wins.
   Look at the cards that Tara and Ali have. Who will win the game?

Jumping Math

1. How many fingers do you have?
2. What comes after the number 15?
3. Can you show me how to add 3 + 2?
4. Can you show me how to subtract 3 from 10?
5. Can you count backwards from 20 to 1?
6. What number comes before 7?

Math Cards

1. Can you add (1 + 6)? Is 7 > or < than 9?
2. Can you skip count backwards by 2 from 10 to 0?
3. Which is lower? (11 - 8) or (9 - 5)?
4. What is the missing number in this sequence: 2, 4, _, 8
5. What is the sequence of this pattern: 11, 8, 5, __?
6.

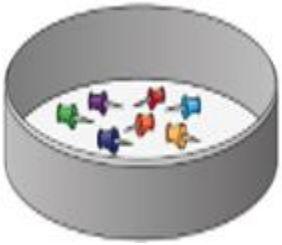

How many pins are in the tin?